CONTESTANT NUMBER:

FOR GRADER USE ONLY Score Test Below: _____ Initials_____ _____ Initials_____ **Papers contending to place:** _____ Initials_____	**University Interscholastic League** **A+ Maps/Graphs/Charts Contest • Answer Sheet**

Write your contestant number in the upper right corner, and circle your grade below.

Circle Grade Level: 5 6 7 8

1.	**A**	**B**	**C**	**D**	26.	**T**	**F**		51.	**A**	**B**	**C**	**D**
2.	**A**	**B**	**C**	**D**	27.	**T**	**F**		52.	**A**	**B**	**C**	**D**
3.	**A**	**B**	**C**	**D**	28.	**T**	**F**		53.	**A**	**B**	**C**	**D**
4.	**A**	**B**	**C**	**D**	29.	**T**	**F**		54.	**A**	**B**	**C**	**D**
5.	**A**	**B**	**C**	**D**	30.	**T**	**F**		55.	**A**	**B**	**C**	**D**
6.	**A**	**B**	**C**	**D**	31.	**A**	**B**	**C**	**D**	56.	**A**	**B**	**C**	**D**
7.	**A**	**B**	**C**	**D**	32.	**A**	**B**	**C**	**D**	57.	**A**	**B**	**C**	**D**
8.	**A**	**B**	**C**	**D**	33.	**A**	**B**	**C**	**D**	58.	**A**	**B**	**C**	**D**
9.	**A**	**B**	**C**	**D**	34.	**A**	**B**	**C**	**D**	59.	**A**	**B**	**C**	**D**
10.	**A**	**B**	**C**	**D**	35.	**A**	**B**	**C**	**D**	60.	**A**	**B**	**C**	**D**
11.	**A**	**B**	**C**	**D**	36.	**A**	**B**	**C**	**D**	61.	**A**	**B**	**C**	**D**
12.	**A**	**B**	**C**	**D**	37.	**A**	**B**	**C**	**D**	62.	**A**	**B**	**C**	**D**
13.	**A**	**B**	**C**	**D**	38.	**A**	**B**	**C**	**D**	63.	**A**	**B**	**C**	**D**
14.	**A**	**B**	**C**	**D**	39.	**A**	**B**	**C**	**D**	64.	**A**	**B**	**C**	**D**
15.	**A**	**B**	**C**	**D**	40.	**A**	**B**	**C**	**D**	65.	**A**	**B**	**C**	**D**
16.	**A**	**B**	**C**	**D**	41.	**T**	**F**		66.	**A**	**B**	**C**	**D**
17.	**A**	**B**	**C**	**D**	42.	**T**	**F**		67.	**A**	**B**	**C**	**D**
18.	**A**	**B**	**C**	**D**	43.	**T**	**F**		68.	**A**	**B**	**C**	**D**
19.	**A**	**B**	**C**	**D**	44.	**T**	**F**		69.	**A**	**B**	**C**	**D**
20.	**A**	**B**	**C**	**D**	45.	**T**	**F**		70.	**A**	**B**	**C**	**D**
21.	**A**	**B**	**C**	**D**	46.	**A**	**B**	**C**	**D**	71.	**T**	**F**	
22.	**A**	**B**	**C**	**D**	47.	**A**	**B**	**C**	**D**	72.	**T**	**F**	
23.	**A**	**B**	**C**	**D**	48.	**A**	**B**	**C**	**D**	73.	**T**	**F**	
24.	**A**	**B**	**C**	**D**	49.	**A**	**B**	**C**	**D**	74.	**T**	**F**	
25.	**A**	**B**	**C**	**D**	50.	**A**	**B**	**C**	**D**	75.	**T**	**F**	

INVITATIONAL 2018-2019

A+ ACADEMICS

University Interscholastic League

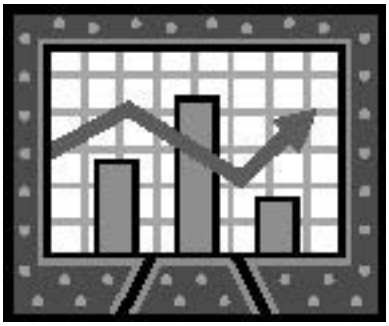

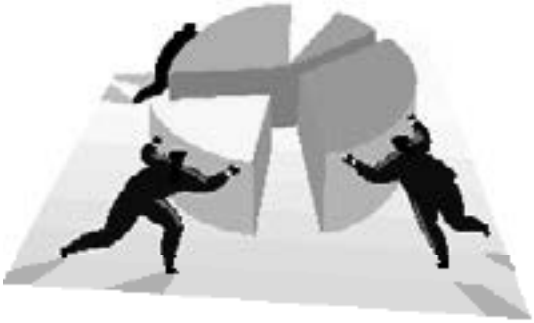

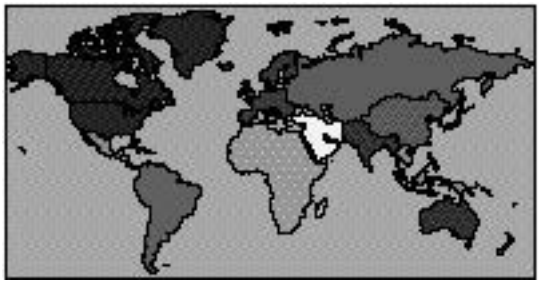

Maps, Graphs & Charts

grades 5 & 6

DO NOT OPEN TEST
UNTIL TOLD TO DO SO

THIS PAGE IS INTENTIONALLY BLANK

Africa Political Relief Map

1. Which of the following countries is the furthest east?
    a. Oman
    b. Chad
    c. Namibia
    d. Senegal

2. The blue lines on the map indicate what?
    a. country boundaries
    b. ocean shore
    c. lakes
    d. rivers

3. How far is it from the capital of Kenya to the capital of Zambia?
    a. about 500 miles
    b. about 800 miles
    c. about 1,200 miles
    d. about 1,500 miles

4. The Nile River does not run through which of the following?
    a. Egypt
    b. Sudan
    c. South Sudan
    d. Gabon

5. The Island of Socotra belongs to what country?
    a. South Africa
    b. Madagascar
    c. Algeria
    d. Yemen

6. Which of the following countries has a capital closest to the Gulf of Sidra?
    a. Tanzania
    b. Libya
    c. Algeria
    d. South Africa

7. What geographic feature forms a boundary between Congo and Tanzania?
    a. Lake Victoria
    b. Lake Tanganyika
    c. Nile River
    d. Congo River

8. Lusaka is the capital of what country?
    a. Zambia
    b. Mali
    c. Morocco
    d. Guinea

9. The medium sized dots on the map represents what?
    a. capitals
    b. cities
    c. historic sites
    d. islands

10. Which of the following cities has the highest population?
    a. Kananga, Congo
    b. Huambo, Angola
    c. Durban, South Africa
    d. Port Harcourt, Nigeria

11. Which of the following capital cities is on an island?
    a. Las Palmas
    b. Windhoek
    c. Tripoli
    d. Moroni

12. St. Helena is a territory of what country?
    a. France
    b. U.K.
    c. Madagascar
    d. South Africa

13. How many miles does one inch represent on the map?
    a. 250 c. 730
    b. 520 d. 940

14. The capital of what country is closest to the largest lake on the continent?
    a. Uganda
    b. Tanzania
    c. Sudan
    d. Benin

15. The Tropic of Cancer runs through which of the following?
    a. Atlas Mountains
    b. Sahara Desert
    c. Gulf of Aden
    d. Namib Desert

Palmer School Carnival

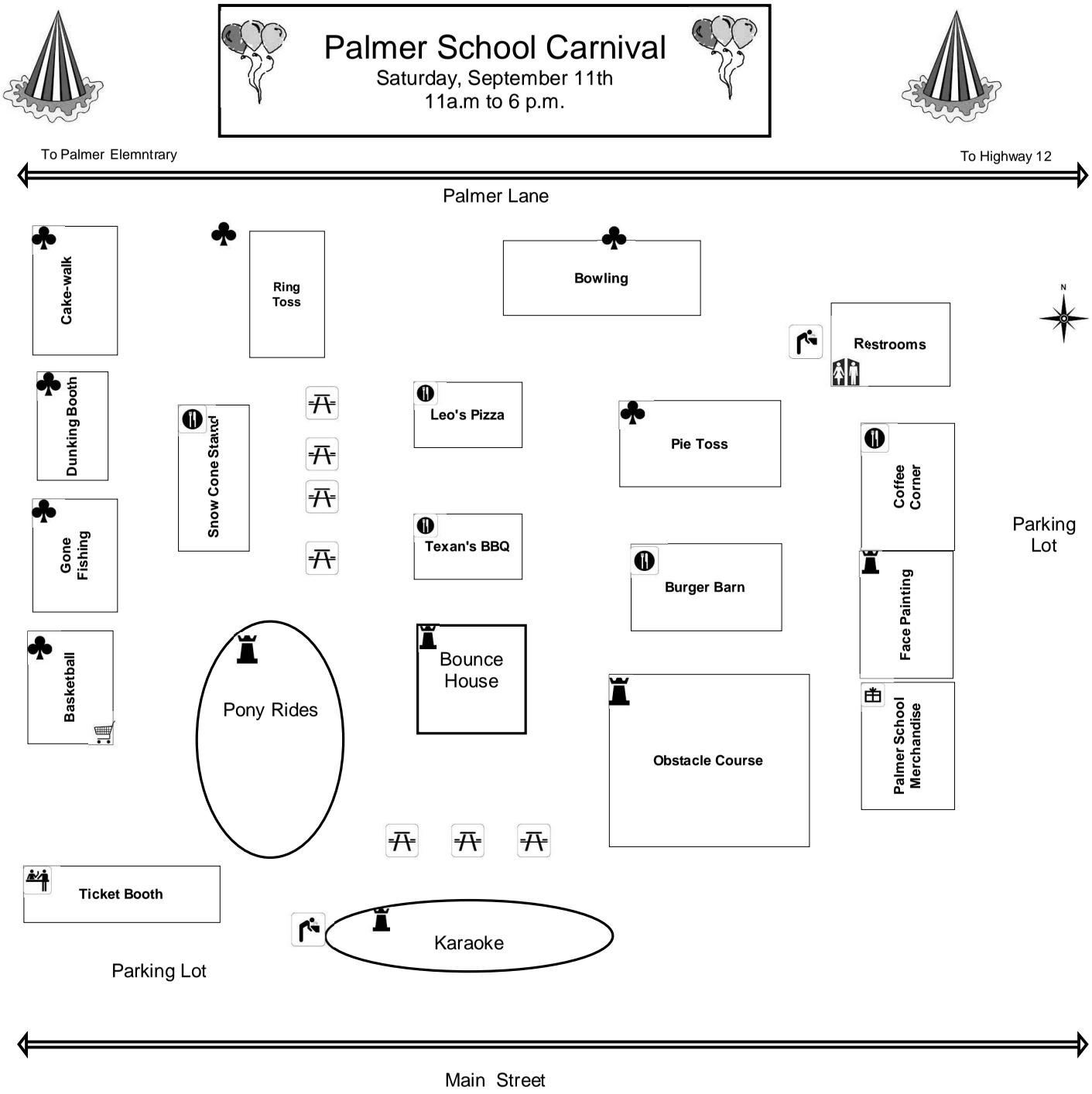

Saturday, September 11th
11a.m to 6 p.m.

Legend

- Carnival Games
- Food Booth
- Ticket Booth
- Activities
- Shops
- Picnic Area
- Water Fountain
- Restroom

Tickets: 20 for $10
50 for $20

Carnival Games: 1 ticket
Activities: 2 tickets

Food Vendors and Shopping Booths are CASH Only

Palmer School Carnival

16. How many different activities are offered at the carnival?
    a. 5
    b. 6
    c. 7
    d. 8

17. What time does the carnival begin?
    a. 8 a.m.
    b. 11 a.m.
    c. 6 p.m.
    d. not indicated

18. Which activity is the furthest east?
    a. obstacle course
    b. bowling
    c. pony rides
    d. ring toss

19. Which food booth is closest to the restrooms?
    a. Coffee Corner
    b. Pie Toss
    c. Burger Barn
    d. Bowling

20. How many parking areas are available?
    a. one
    b. two
    c. three
    d. 0

21. Which street runs to Highway 12?
    a. Main Street
    b. Palmer Street
    c. Carnival Lane
    d. Palmer Lane

22. Face painting costs how many tickets?
    a. 0 (free)
    b. 1
    c. 2
    d. 3

23. How many places are there to use tickets?
    a. 10
    b. 11
    c. 12
    d. 13

24. Which activity is closest to the southern parking lot?
    a. Ticket Booth
    b. Karaoke
    c. Face Painting
    d. Basketball

25. Which food stand is nearest most of the carnival games?
    a. Snow Cone Stand
    b. Coffee Corner
    c. Pie Toss
    d. Cake-Walk

TRUE/FALSE

26. The pie toss is cash only.

27. Heading west from Highway 12 will take you to the carnival.

28 Karaoke performances are probably viewable from one of the picnic areas.

29. Going on the pony rides costs twice as many tickets as bowling.

30. The carnival takes place on the Palmer Elementary campus.

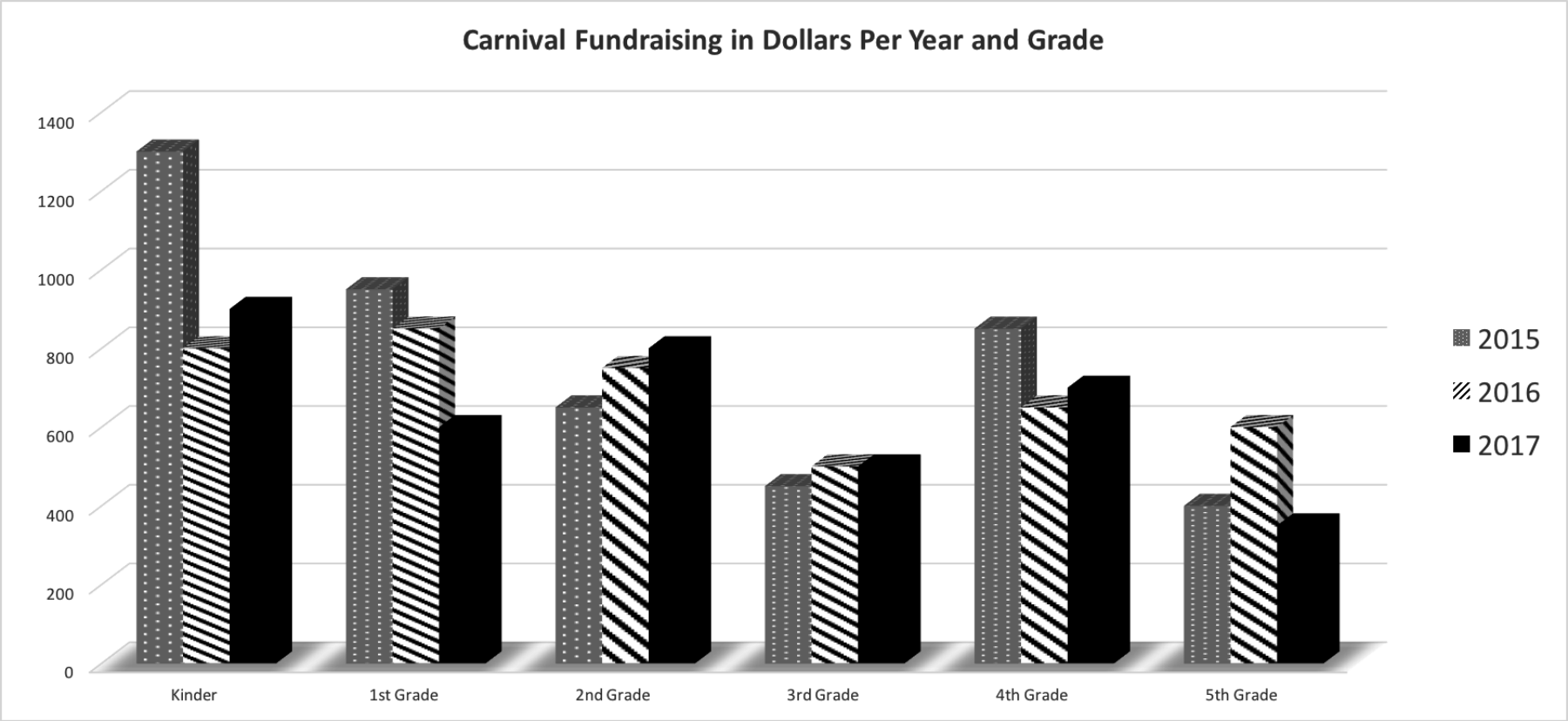
Carnival Fundraising in Dollars Per Year and Grade
1400
1200
1000
800
600
400
200
0
Kinder
1st Grade
2nd Grade
3rd Grade
4th Grade
5th Grade
2015
2016
2017

Carnival Fund Raising in Dollars Per Year and Grade

31. What information is depicted on the y axis?
    a. the year
    b. the class
    c. amount raised in dollars
    d. amount raised per individual booth

32. What do the solid black bars represent?
    a. amount raised in dollars
    b. amount raised per individual booth
    c. the year 2016
    d. the year 2017

33. Which grade raised the most money over the years shown?
    a. kinder
    b. first
    c. second
    d. third

34. Which grade had the lowest amount raised in a single year?
    a. 3rd grade
    b. 4th grade
    c. 5th grade

35. Which grade increased the amount raised every year?
    a. kinder
    b. first
    c. second
    d. third

36. Which year had the lowest total amount for all grades?
    a. 2015
    b. 2016
    c. 2017
    d. 2018

37. Which grade had the highest increase in the amount raised compared to the previous year?
    a. 2nd grade
    b. 3rd grade
    c. 4th grade
    d. 5th grade

38. In how many years did the 4th grade raise more than the 1st grade?
    a. 0
    b. 1
    c. 2
    d. 3

39. 2016 saw the lowest amount raised for how many of the grades?
    a. 0
    b. 1
    c. 2
    d. 3

40. What was the smallest amount raised by any grade in a single year?
    a. 200
    b. 350
    c. 500
    d. 550

TRUE/FALSE

41. The total amount raised by all grades combined went down each year.

42. Fund raising for 3rd grade increased every year.

43. The amounts for all grades combined has tended to increase year by year.

44. The highest amount raised in a single year was by the kinder class.

45. The fifth graders always raised the least amount of money.

THIS PAGE IS INTENTIONALLY BLANK

Antarctica and the Arctic

46. Calving results in the formation of what?
    a. new land masses
    b. icebergs
    c. glaciers
    d. islands

47. The red dots on the land cover map indicate what?
    a. research stations
    b. cities
    c. capitals
    d. disputed zones

48. What is the elevation of Vinson Massif?
    a. about 10,000 feet
    b. about 15,000 feet
    c. about 22,000 feet
    d. about 25,000 feet

49. The Maitri Research Station is run by what country?
    a. India
    b. Russia
    c. China
    d. United States

50. How thick is the ice cap on the Polar Plateau?
    a. up to 2.5 miles thick
    b. up to 3.5 miles thick
    c. up to 5 miles thick
    d. up to 10 miles thick

51. What lies at a latitude of 90° south and a longitude of 0°?
    a. the Prime Meridian
    b. Southern Ocean
    c. South Pole
    d. Vinson Massif

52. Pink areas indicate what type of land cover?
    a. tundra
    b. glacier
    c. semi-desert
    d. frozen lakes

53. Compared to the Arctic, Antarctica is…
    a. much colder
    b. further west
    c. at a lower elevation
    d. further east

54. How much of the world's land mass is covered by permafrost?
    a. about 25%
    b. about 50%
    c. about 66%
    d. about 75%

55. The Prime Meridian runs through the capital of what country?
    a. Russia
    b. Canada
    c. China
    d. U.K.

56. The land cover of Greenland is mainly of what type?
    a. tundra
    b. grassland
    c. glacier
    d. cropland

57. What does the blue dotted line indicate?
    a. international boundary
    b. continental boundary
    c. disputed boundary
    d. Prime Meridian

58. The Amur River runs through what country?
    a. Russia
    a. Russia
    c. Greenland
    d. China

59. Antarctica accounts for what portion of the earths fresh water?
    a. 50%
    b. 60%
    c. 70%
    d. 80%

60. The average minimum ice extent at the North pole is in what month?
    a. April
    b. June
    c. September
    d. October

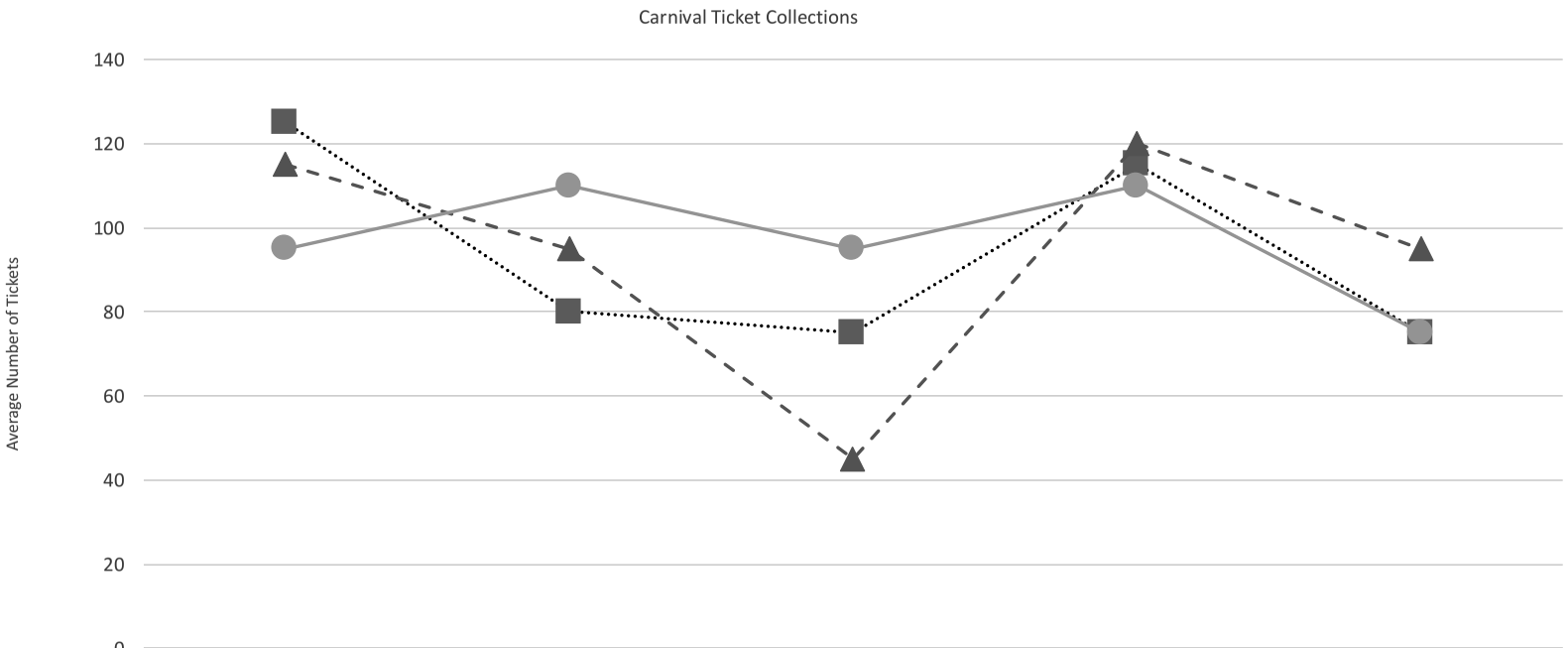

	Karaoke	Ring Toss	Pie Toss	Dunking Booth	Face Painting
2017	125	80	75	115	75
2016	115	95	45	120	95
2015	95	110	95	110	75

Carnival Ticket Collections

61. What year did the ring toss bring in the most tickets?
    a. 2017
    b. 2016
    c. 2015

62. How many booths are represented in this graph?
    a. one
    b. three
    c. five
    d. seven

63. In 2016, what booth collected the most tickets?
    a. the dunking booth
    b. karaoke
    c. the ring toss
    d. face painting

64. What does the solid line represent?
    a. the year 2017
    b. the year 2016
    c. the year 2015

65. In how many years did the ring toss collect more than the pie toss?
    a. two
    b. one
    c. none
    d. three

66. Which booth had the highest drop-off in tickets from the previous year?
    a. karaoke
    b. ring toss
    c. dunking booth
    d. pie toss

67. What does the triangle represent?
    a. number of tickets in 2017
    b. number of tickets in 2016
    c. number of tickets in 2015

68. What booth collected the most tickets for all three years combined?
    a. karaoke
    b. ring toss
    c. pie toss
    d. dunking booth
    e. face painting

69. How many times did the same booth collect the same number of tickets in different years?
    a. 0
    b. 1
    c. 2

70. Which booth stayed above 100 tickets collected for all three years?
    a. karaoke
    b. ring toss
    c. dunking booth
    d. face painting

TRUE/FALSE

71. The ring toss is the only booth that has collected less tickets each year.

72. The graph indicates how many people attended the carnival.

73. The lowest number of tickets collected in a single booth occurred in 2016.

74. The most consistent number of tickets collected was in the dunking booth.

75. The graph indicates that booths closer to where ticket sales occur tend to collect more tickets.

University Interscholastic League
A+ Maps/Graphs/Charts Contest • 2018-2019
5/6 Invitational
Answer Key

1. **B**
2. **D**
3. **C**
4. **D**
5. **D**
6. **B**
7. **B**
8. **A**
9. **B**
10. **C**
11. **D**
12. **B**
13. **C**
14. **A**
15. **B**
16. **A**
17. **B**
18. **A**
19. **A**
20. **B**
21. **D**
22. **C**
23. **C**
24. **B**
25. **A**
26. **F**
27. **T**
28. **T**
29. **T**
30. **F**
31. **C**
32. **D**
33. **A**
34. **C**
35. **C**
36. **C**
37. **D**
38. **B**
39. **C**
40. **B**
41. **T**
42. **F**
43. **F**
44. **T**
45. **F**
46. **B**
47. **A**
48. **B**
49. **A**
50. **A**
51. **C**
52. **A**
53. **A**
54. **A**
55. **D**
56. **C**
57. **B**
58. **D**
59. **C**
60. **C**
61. **C**
62. **C**
63. **A**
64. **C**
65. **D**
66. **D**
67. **B**
68. **D**
69. **B**
70. **C**
71. **T**
72. **F**
73. **T**
74. **T**
75. **F**

INVITATIONAL 2018-2019

A+ ACADEMICS

University Interscholastic League

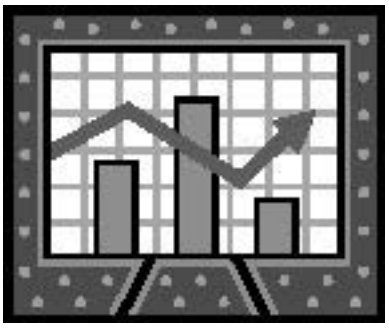

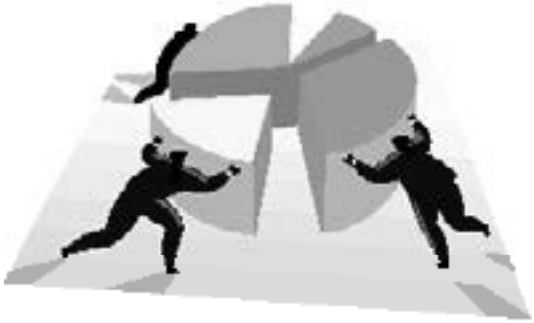

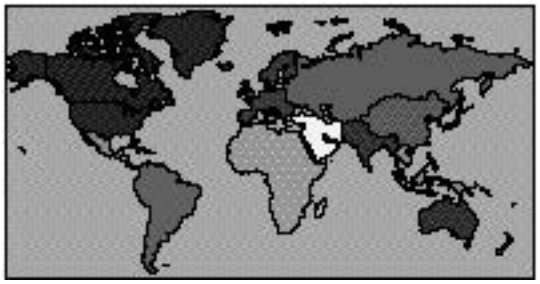

Maps, Graphs & Charts

grades 7 & 8

DO NOT OPEN TEST
UNTIL TOLD TO DO SO

THIS PAGE IS INTENTIONALLY BLANK

South America

1. What country has two of the largest urban areas in South America?
   a. Brazil
   b. Argentina
   c. Colombia
   d. Peru

2. How many miles does one inch equal on the elevation map cross-section?
   a. 1,000
   b. 315
   c. 220
   d. 100

3. What is the climate type for most of central Brazil?
   a. tropical
   b. savanna
   d. marine
   d. humid subtropical

4. The highest elevations are found in what area of the continent?
   a. near the northern coast
   b. near the eastern coast
   c. near the southern coast
   d. near the western coast

5. Which city in Argentina has the largest population?
   a. Rosario
   b. La Plata
   c. Formosa
   d. Buenos Aires

6. Which of the following countries has the highest percentage of indigenous descendants?
   a. Bolivia
   b. Colombia
   c. Venezuela
   d. Guyana

7. The Uruguay River forms part of the border between Argentina and what other country?
   a. Chile
   b. Brazil
   c. Bolivia
   d. Paraguay

8. Glacier land cover can be found in what country?
   a. Chile
   b. Suriname
   c. Ecuador
   d. Guyana

9. What do the pink lines on the land cover map represent?
   a. shift in land cover type
   b. time zone boundary
   c. latitude lines
   d. international boundary

10. What country's capital is closest to the Equator?
    a. Ecuador
    b. Brazil
    c. Colombia
    d. Peru

11. What percentage of modern medicine is developed from rain forest plants?
    a. 15%
    b. 20%
    c. 25%
    d. 30%

12. Which of the following resources can be found in French Guiana?
    a. oil
    b. natural gas
    c. iron
    d. gold

13. The Falkland Islands are a territory of what country?
    a. U.S.
    b. U.K.
    c. Brazil
    d. France

14. What is the elevation of Mt. Chimborazo in Ecuador?
    a. about 10,000 feet
    b. about 15,000 feet
    c. about 20,000 feet
    d. about 25,000 feet

15. Which of the following crops grows best at higher elevations?
    a. barley
    b. bananas
    c. rice
    d. cacao

Trinity Park: *Mountain Bike Trails*

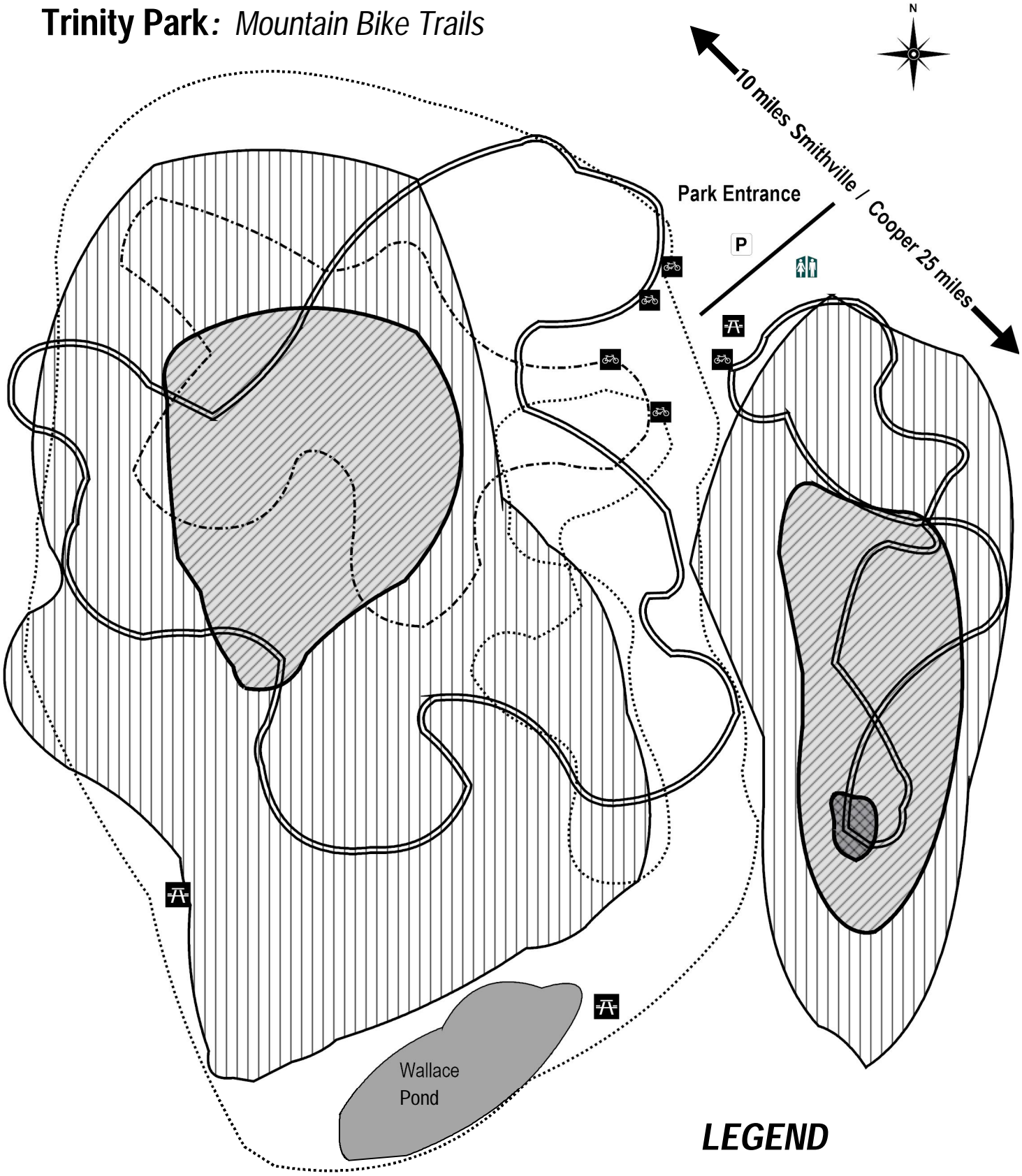

LEGEND

Easiest Trails

Advanced Trails

Expert Trails

Elevation in Feet

600-700

300-600

100-300

Parking P

Bathroom

Picnic Area

Bike Trail Start

1 inch = .5 miles

Trinity Park: Mountain Bike Trails

16. What does the symbol of the bike represent?
    a. bike repair shop
    b. picnic area
    c. bike trail start
    d. bathrooms

17. How many types of bike trails are there in the park?
    a. 1
    b. 2
    c. 3
    d. 4

18. Two inches on the map would equal how many miles?
    a. .5
    b. 1
    c. 2
    d. 4

19. What does the solid double line represent?
    a. highway
    b. easy trail
    c. advanced trail
    d. expert trail

20. Which type of trail goes the furthest south?
    a. highway
    b. easy trail
    c. advanced trail
    d. expert trail

21. How many parking areas are indicated on the map?
    a. 0
    b. 1
    c. 2
    d. 3

22. What is the highest elevation on the map?
    a. 100-300 feet
    b. 300-600
    c. 600-700
    d. 700-900

23. How many miles is it to the nearest town?
    a. 5
    b. 10
    c. 20
    d. not indicated on the map

24. What type of trail goes through the highest elevation?
    a. highway
    b. easy trail
    c. advanced trail
    d. expert trail

25. How many advanced trails are there?
    a. 1.
    b. 2
    c. 3
    d. 4

TRUE/FALSE

26. One of the advanced trails runs just south of Wallace Pond.

27. Cooper is 25 miles north of the park.

28. There are an equal number of expert and easy trails.

29. There are more picnic areas by the advanced trails than there are by the other types of trails.

30. The highest elevation an easy trail reaches is the 100-300 feet level.

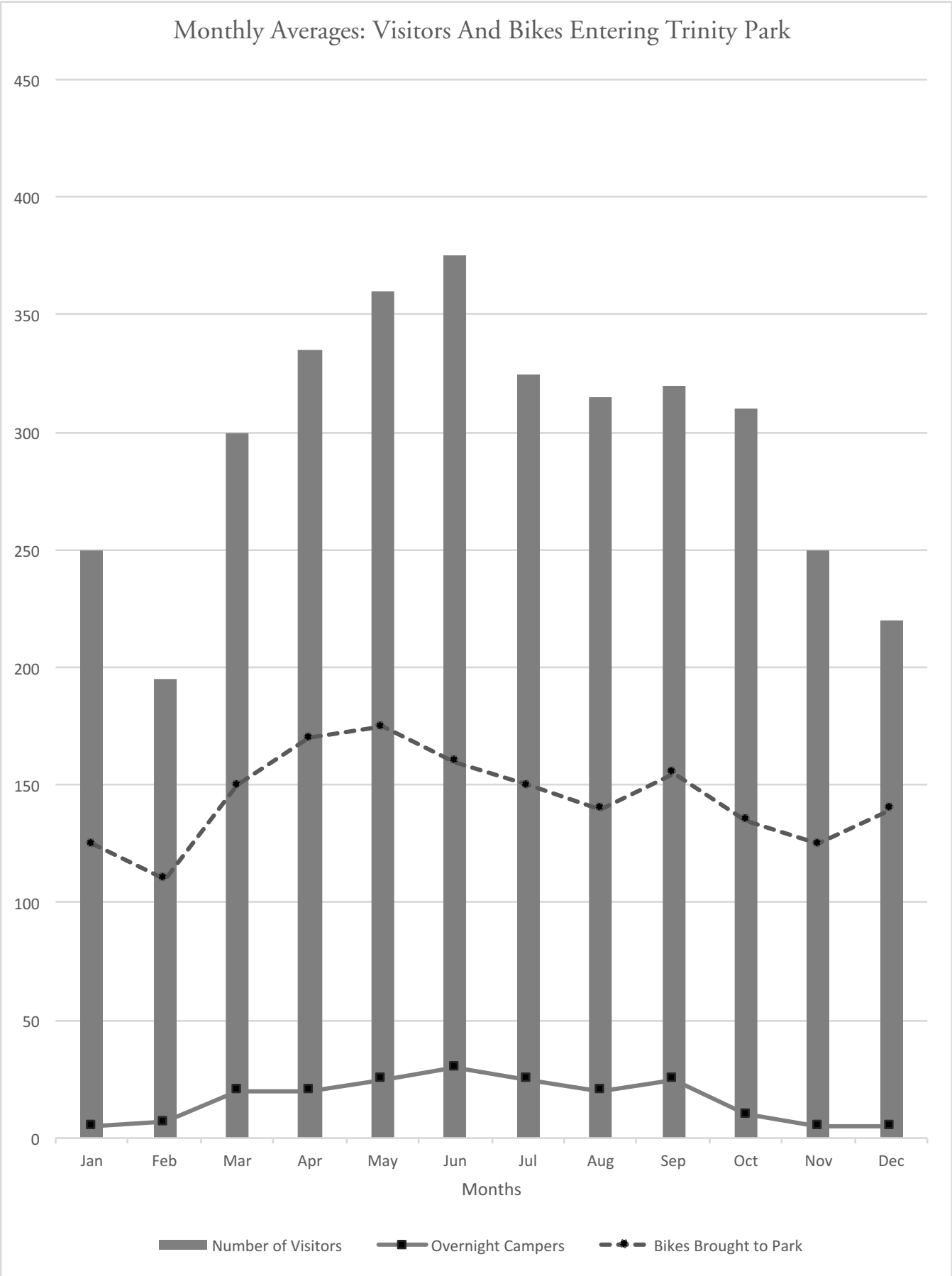
Monthly Averages: Visitors And Bikes Entering Trinity Park
450
400
350
300
250
200
150
100
50
0
Jan
Feb
Mar
Apr
May
Jun
Jul
Aug
Sep
Oct
Nov
Dec
Months
Number of Visitors
Overnight Campers
Bikes Brought to Park

Trinity Park: Monthly Averages

31. What does the dotted line represent?
    a. number of visitors per month
    b. overnight campers
    c. bikes brought into park
    d. average temperatures for each month

32. Which month had the fewest number of visitors?
    a. September
    b. May
    c. August
    d. November

33. What information is shown on the x axis?
    a. the month
    b. number of visitors
    c. overnight campers
    d. bikes brought into park

34. In how many months were more than 100 bikes brought into the park?
    a. 0
    b. 6
    c. 8
    d. 12

35. What month had the highest number of bikes in the park?
    a. May
    b. June
    c. July
    d. August

36. The information on the graph represents what year?
    a. 2017
    b. 2018
    c. 2019
    d. not indicated

37. How many months were there around 10 overnight campers?
    a. 2
    b. 5
    c. 6
    d. 0

38. Which two months had the same number of total visitors?
    a. March and September
    b. April and August
    c. February and June
    d. January and November

39. The biggest drop in the number of visitors happened in what month?
    a. September
    b. October
    c. November
    d. December

40. May saw the highest numbers for what single category?
    a. number of visitors per month
    b. bikes brought to park
    c. overnight campers
    d. none

TRUE/FALSE

41. The month with the highest number of visitors also had the highest number of overnight campers.

42. Compared to the previous month, when the number of visitors rises, the number of bikes in the park also rises.

43. February had the lowest numbers for all three categories.

44. Summer months have more overnight campers than winter months.

45. May saw an increase in call three categories.

THIS PAGE IS INTENTIONALLY BLANK

North America

46. Which of the following is an agricultural product of New Mexico?
    a. beef
    b. dairy
    c. corn
    d. wheat

47. Most of the east coast of the United States falls into what rainfall range?
    a. 10-20 inches
    b. 20-40 inches
    c. 40-80 inches
    d. over 80 inches

48. The largest urban area is in what country?
    a. Greenland
    b. Canada
    c. U.S.
    d. Mexico

49. The climate of Greenland is mainly of what type?
    a. marine
    b. tundra
    c. ice cap
    d. highland

50. The Bering Strait forms a boundary between the U.S. and what other country?
    a. Russia
    b. Canada
    c Mexico
    d. Greenland

51. How far is between the capitals of Belize and Panama?
    a. about 400 miles
    b. about 800 miles
    c. about 1,600 miles
    d. about 3,200 miles

52. Being on the leeward side of a mountain range results in which of the following?
    a. more rain
    b. less rain
    c. longer winters
    d. longer summers

53. Which of the following countries in not part of CAFTA-DR?
    a. Mexico
    b. U.S.
    c. Honduras
    d. Nicaragua

54. The largest percentage of immigrants to the U.S. are from where?
    a. Asia
    b. South America
    c. Middle America
    d. Europe

55. The dotted lines on the political relief map of Canada indicate what?
    a. international boundary
    b. national boundary
    c. province boundary
    d. country boundary

56. Forests cover how much of Canada?
    a. 30%
    b. 40%
    c. 50%
    d. 60%

57. Volcanoes are most active in which area?
    a. North American Plate
    b. Pacific Plate
    c. Caribbean Plate
    d. South American Plate

58. Which of the following is Cuba's primary trade partner?
    a. U.S.
    b. China
    c. Venezuela
    d. European Union

59. What is the fastest growing means of transportation in the U.S.?
    a. air
    b. car
    c. bus
    d. train

60. Which of the following statements about U.S. farms is not true?
    a. the number of farms is decreasing
    b. farm sizes are decreasing
    c. farm population has been decreasing
    d. all are true

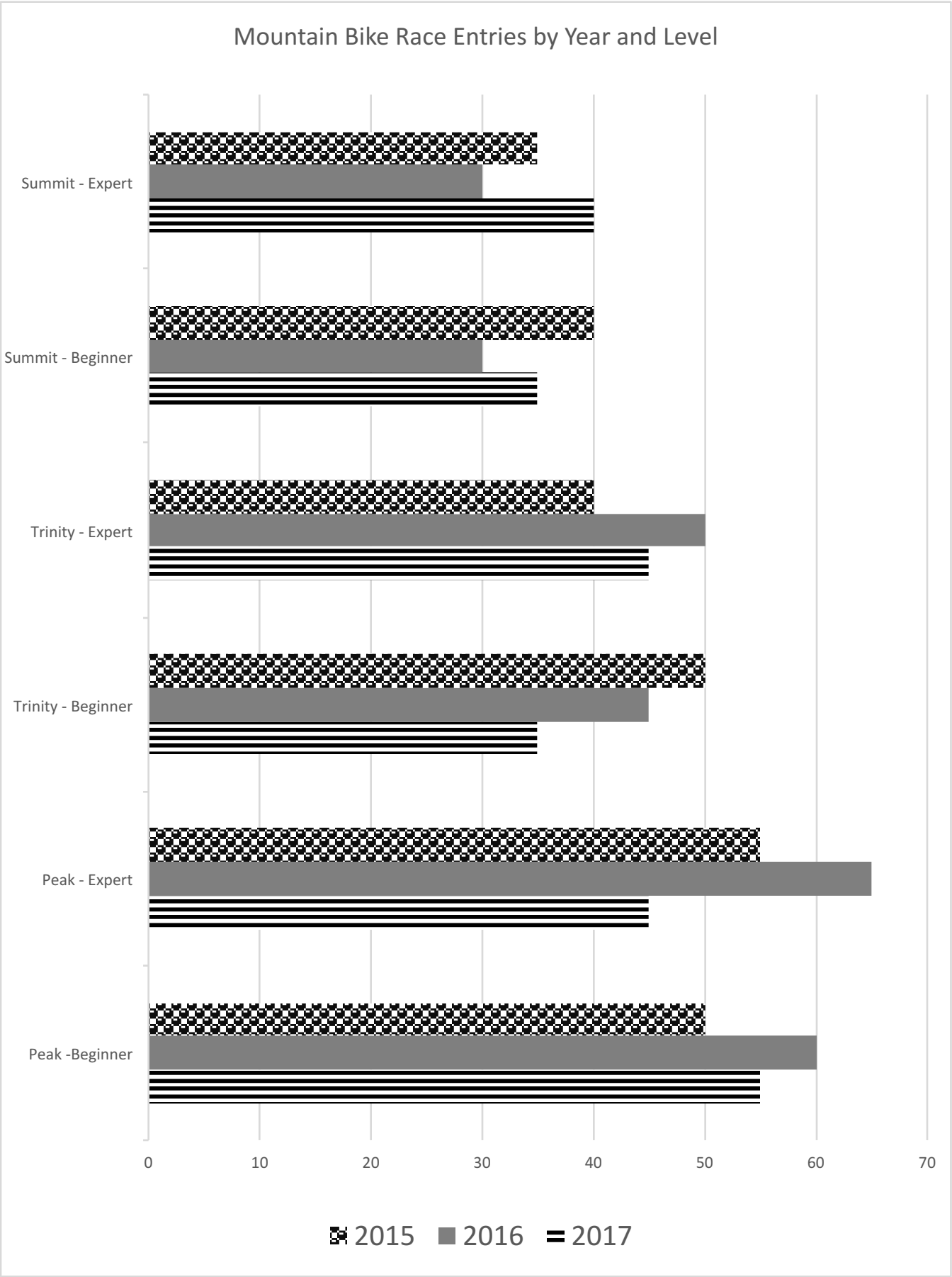
Mountain Bike Race Entries by Year and Level
Summit - Expert
Summit - Beginner
Trinity - Expert
Trinity - Beginner
Peak - Expert
Peak -Beginner
0
10
20
30
40
50
60
70
2015
2016
2017

Mountain Bike Race Entries by Year and Level

61. How many years are represented on the graph?
    a. three
    b. four
    c. five
    d. six

62. What does the striped bar represent?
    a. the year 2015
    b. the year 2016
    c. the year 2017

63. What year did Summit have more beginners than experts?
    a. 2015
    b. 2016
    c. 2017

64. Which year had the highest total entries?
    a. 2015
    b. 2016
    c. 2017

65. How many categories per year are displayed?
    a. one
    b. two
    c. three
    d. four

66. How many different race locations are on the graph?
    a. one
    b. two
    c. three
    d. four

67. Which race had the most beginners in a single year?
    a. Summit
    b. Trinity
    c. Peak

68. What year had the highest total amount of experts for all locations?
    a. 2015
    b. 2016
    c. 2017

69. How many times did beginners outnumber the experts at Peak?
    a. 6
    b. 5
    c. 3
    d. 1

70. Which single race category had the highest participation in 2016?
    a. Summit- Expert
    b. Summit- Beginner
    c. Trinity- Beginner
    d. Peak- Expert

TRUE/FALSE

71. The least popular expert site was Summit for all three years.

72. Summit had an equal number of experts and beginners in 2016.

73. The graph indicates races held later in the year have higher participation.

74. Trinity had higher participation than Summit every year in every category.

75. The x axis provides information on the number of participants.

University Interscholastic League
A+ Maps/Graphs/Charts Contest • 2018-2019
7/8 Invitational
Answer Key

1. **A**
2. **B**
3. **B**
4. **D**
5. **D**
6. **A**
7. **B**
8. **A**
9. **D**
10. **A**
11. **C**
12. **D**
13. **B**
14. **C**
15. **A**
16. **C**
17. **C**
18. **B**
19. **D**
20. **B**
21. **B**
22. **C**
23. **B**
24. **D**
25. **A**
26. **F**
27. **F**
28. **T**
29. **F**
30. **T**
31. **C**
32. **D**
33. **A**
34. **D**
35. **A**
36. **D**
37. **B**
38. **D**
39. **C**
40. **B**
41. **T**
42. **F**
43. **F**
44. **T**
45. **T**
46. **B**
47. **C**
48. **D**
49. **C**
50. **A**
51. **B**
52. **B**
53. **A**
54. **C**
55. **C**
56. **B**
57. **C**
58. **D**
59. **A**
60. **B**
61. **A**
62. **C**
63. **A**
64. **B**
65. **B**
66. **C**
67. **C**
68. **B**
69. **D**
70. **D**
71. **T**
72. **T**
73. **F**
74. **F**
75. **T**

FALL/WINTER DISTRICT 2018-2019

A+ ACADEMICS

University Interscholastic League

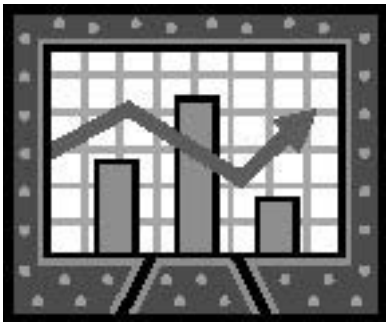

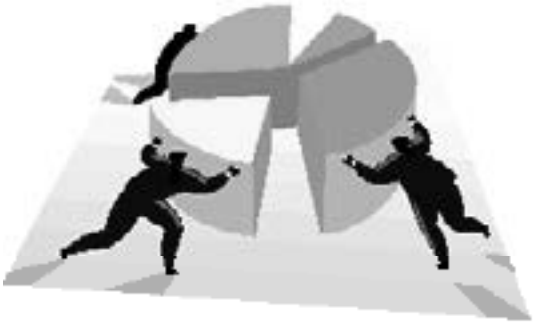

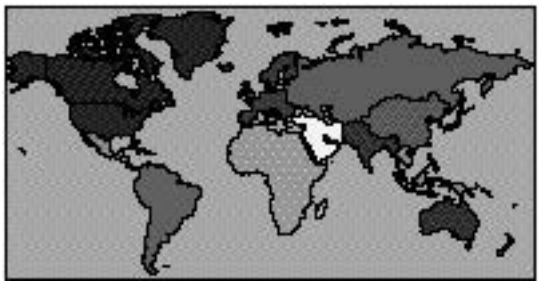

Maps, Graphs & Charts

grades 5 & 6

DO NOT OPEN TEST
UNTIL TOLD TO DO SO

PAGE IS INTENTIONALLY BLANK

Europe Political Relief Map

1. The Bay of Biscay is off the west coast of what country?
    a. France
    b. Norway
    c. Greece
    d. Spain

2. What country's capital is closest to the Arctic Circle?
    a. Denmark
    b. Finland
    c. Iceland
    d. Sweden

3. Two inches on the map equals how many miles?
    a. 150
    b. 275
    c. 300
    d. 550

4. How far is it from the capital of Romania to the capital of Hungary?
    a. about 100 miles
    b. about 200 miles
    c. about 400 miles
    d. about 800 miles

5. What would dotted red lines on the map indicate?
    a. continental boundary
    b. international boundary
    c. time zone
    d. other

6. The island of Bornholm is a territory of what country?
    a. Italy
    b. Ireland
    c. Ukraine
    d. Denmark

7. Sicily is separated from the African continent by what body of water?
    a. Black Sea
    b. Caspian Sea
    c. Mediterranean Sea
    d. North Sea

8. Which of the following Russian cities has the smallest population?
    a. Samara
    b. St. Petersburg
    c. Tver
    d. Volgograd

9. What country capital can be found on the Prime Meridian?
    a. London
    b. Paris
    c. Valencia
    d. None

10. Where can the Caucasus Mountains be found?
    a. Central Germany
    b. Eastern Italy
    c. Southern Russia
    d. Western France

11. Which of the following has land on two continents?
    a. Finland
    b. Iceland
    c. Portugal
    d. Kazakhstan

12. Which of the following countries has two national capitals?
    a. Netherlands
    b. Romania
    c. Russia
    d. None

13. The black square for Vatican City indicates what?
    a. disputed territory
    b. religious center
    c. small country
    d. second country capital

14. The Volga River is located in what country?
    a. Belarus
    b. Russia
    c. Germany
    d. Ukraine

15. The Ionian Islands are part of what country?
    a. Greece
    b. Russia
    c. Spain
    d. Sweden

Star City Summer Film Festival

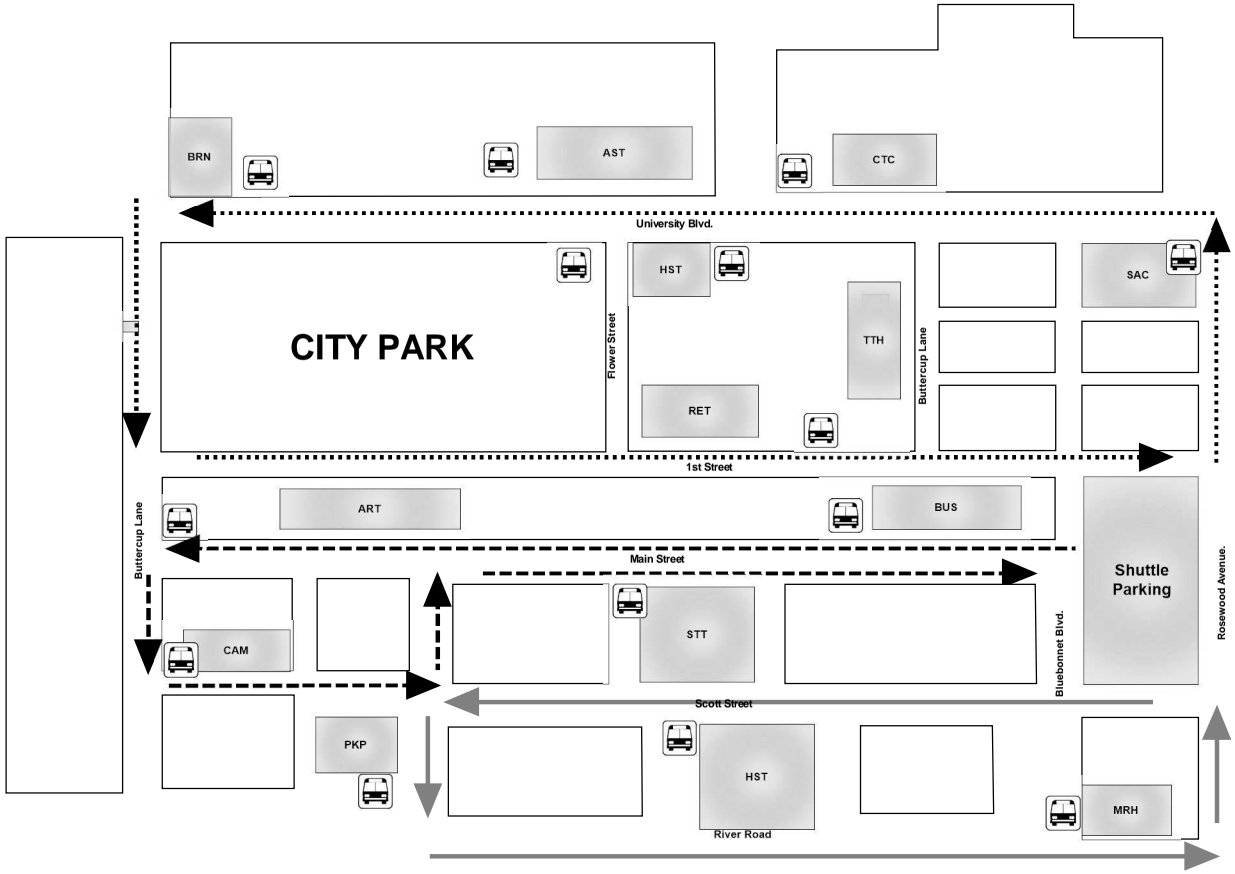

Venues

Art Art House Theatre
AST Astro Hotel
Brn Burn Museum
BUS Business College
CAM Camera Shoppe
CTC City Center
GGL Glover Gallery
HST History Museum
MRH Moore House
PKP Park Plaza
RET Regal Theatre
SAC Summer Art Center
STT Sunset Theatre
TTH Torres Theatre

University Shuttle

Main Street Shuttle

Scott Street Shuttle

Film Festival Shuttle
Shuttle Hours: 11 a.m
to 1:00 a.m.

Star City Summer Film Festival

16. How many different shuttle lines are available?

    a. 3
    b. 5
    c. 7
    d. 9

17. Which of the following venues is the furthest west on the map?
    a. Art House Theatre
    b. Burn Museum
    c. Park Plaza
    d. Sunset Theatre

18. What time does the shuttle stop running?
    a. 11:00 a.m.
    b. 11:00 p.m.
    c. 1:00 a.m.
    d. 1:00 p.m.

19. Which shuttle route runs on River Road?
    a. River Road Shuttle
    b. University Shuttle
    c. Main Street Shuttle
    d. Scott Street Shuttle

20. How many parking areas are indicated on the map?
    a. one
    b. two
    c. three
    d. 0

21. What venue is on the corner of University and Flower?
    a. Astro Hotel
    b. History Museum
    c. Park Place
    d. Palmer Lane

22. Which shuttle would you take to the Art House Theatre?
    a. River Road Shuttle
    b. University Shuttle
    c. Main Street Shuttle
    d. Scott Street Shuttle

23. How many venues are indicated on the map?
    a. 8
    b. 10
    c. 12
    d. 14

24. Which shuttle has the shortest route?
    a. River Road Shuttle
    b. University Shuttle
    c. Main Street Shuttle
    d. Scott Street Shuttle

25. How many venues are south of River Road?
    a. 0
    b. 7
    c. 14
    d. 15

TRUE/FALSE

26. Every venue has an individual shuttle stop.

27. Heading south on Flower Street will take you to the Art House Theatre.

28. The Main Street Shuttle services the most venues.

29. The map does not indicate shuttle prices.

30. The bus symbol indicates a shuttle stop.

Distribution of Films by Genre and Month (2009 to 2017)

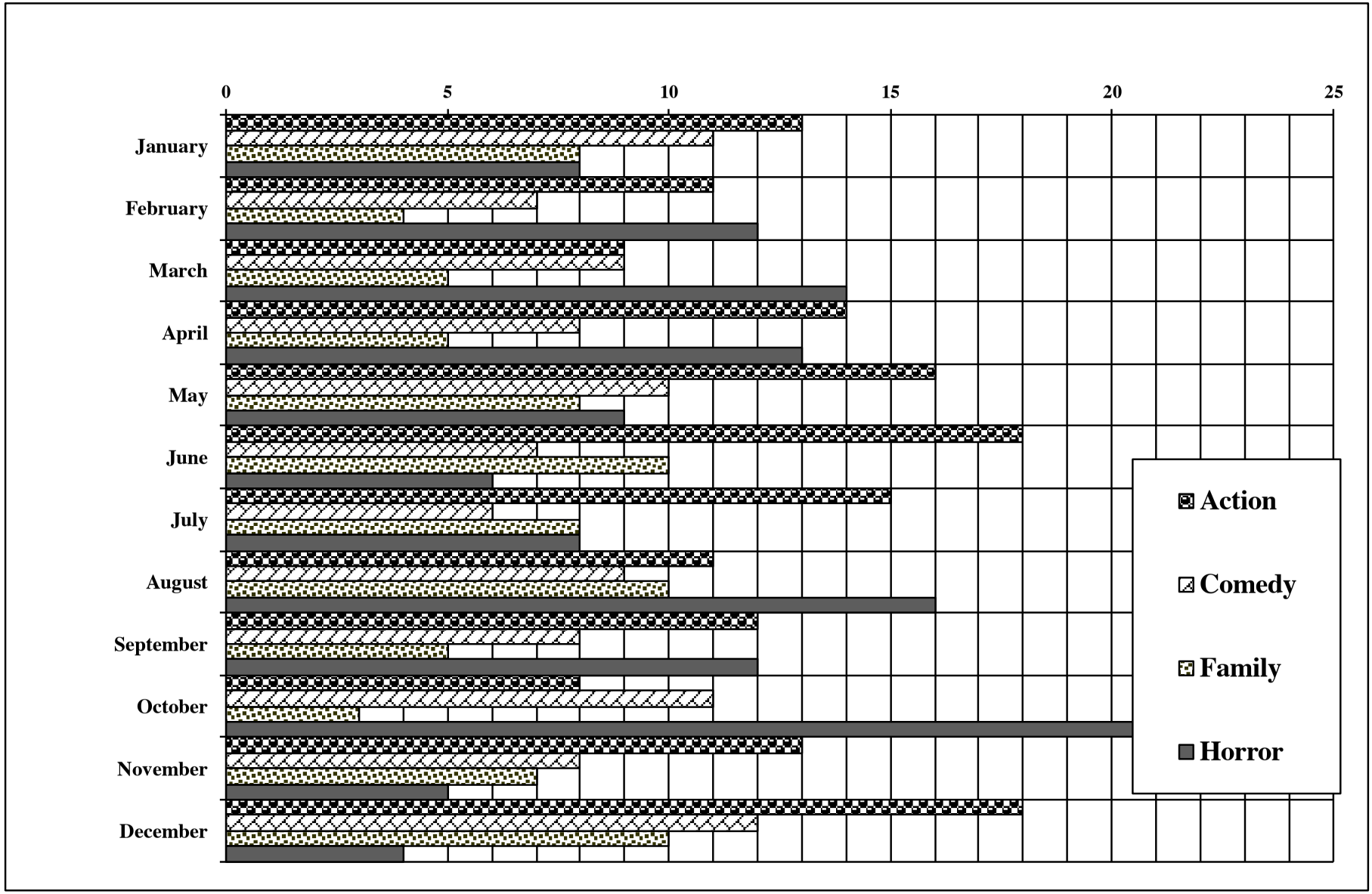

Distribution of Film Releases by Genre and Month (2009-2017)

31. How many years are covered by the graph?
    a. 5
    b. 6
    c. 7
    d. 8

32. How many genres are displayed on the graph?
    a. 4
    b. 8
    c. 12
    d. 16

33. What does the solid grey bar represent?
    a. month of January
    b. month of December
    c. the Family genre
    d. the Horror genre

34. Which genre had the fewest releases in a single month?
    a. Action
    b. Comedy
    c. Family
    d. Horror

35. Which genre had the highest number of releases overall?
    a. Action
    b. Comedy
    c. Family
    d. Horror

36. What month had the highest number for the Horror genre?
    a. April
    b. August
    c. October
    d. December

37. Which genre had the lowest number of releases in the month of December?
    a. Action
    b. Comedy
    c. Family
    d. Horror

38. In how many months did Comedy films outpace Action films?
    a. 0
    b. 1
    c. 2
    d. 3

39. Which month had the lowest number of films released overall?
    a. July
    b. August
    c. November
    d. December

40. How many Comedy films were released in May?
    a. 5
    b. 10
    c. 15
    d. 20

TRUE/FALSE

41. February had the fewest amount of releases across all genres.

42. Family films always have the fewest number of releases in a month.

43. The Horror genre had the highest number of releases in a single month.

44. The graph indicates that Action movies make the most money.

45. Releases of Action movies peak in December and June.

PAGE IS INTENTIONALLY BLANK

South America Land Cover and Elevation Maps

46. Elevations of over 10,000 feet can mostly be found near which coast?
    a. eastern
    b. western
    c. northern
    d. southern

47. In the cross section, one inch equals how many miles?
    a. 37
    b. 200
    c. 315
    d. 589

48. What do the pink lines on the map indicate?
    a. continental boundary
    b. international boundary
    c. disputed boundary
    d. longitudes

49. What is the elevation of Agulhas Negras?
    a. 2,787 feet
    b. 9,144 feet
    c. 20,702 feet
    d. 22,572 feet

50. Montevideo is the capital of what country?
    a. Brazil
    b. Colombia
    c. Peru
    d. Uruguay

51. Which of the following cities has the smallest population?
    a. Belem, Brazil
    b. Rio de Janeiro, Brazil
    c. Recife, Brazil
    d. Punta Arenas, Chile

52. The Parana River flows through which of these countries?
    a. Brazil
    b. Chile
    c. Guyana
    d. Costa Rica

53. Which of the following capital cities is the furthest south?
    a. Belem
    b. Asuncion
    c. La Paz
    d. Sucre

54. Which country is not on the Equator?
    a. Brazil
    b. Chile
    c. Colombia
    d. Ecuador

55. Which country capital is at the highest elevation?
    a. Buenos Aires, Argentina
    b. Paramaribo, Suriname
    c. Sucre, Bolivia
    d. Caracas, Venezuela

56. The elevation of the Amazon Basin is mostly at what level?
    a. 0 to 500 feet
    b. 2,000 to 5,000 feet
    c. 5,000 to 10,000 feet
    d. 10,000 to 20,000 feet

57. Lake Titicaca lies at what elevation level?
    a. 0 to 500 feet
    b. 2,000 to 5,000 feet
    c. 5,000 to 10,000 feet
    d. 10,000 to 20,000 feet

58. The Drake Passage is off the southern coast of what country?
    a. Brazil
    b. Chile
    c. Colombia
    d. Ecuador

59. The Uruguay River forms part of the border between Argentina and what other country?
    a. Brazil
    b. Colombia
    c. Chile
    d. Paraguay

60. Which country is not displayed in the cross section?
    a. Brazil
    b. Bolivia
    c. Peru
    d. Colombia

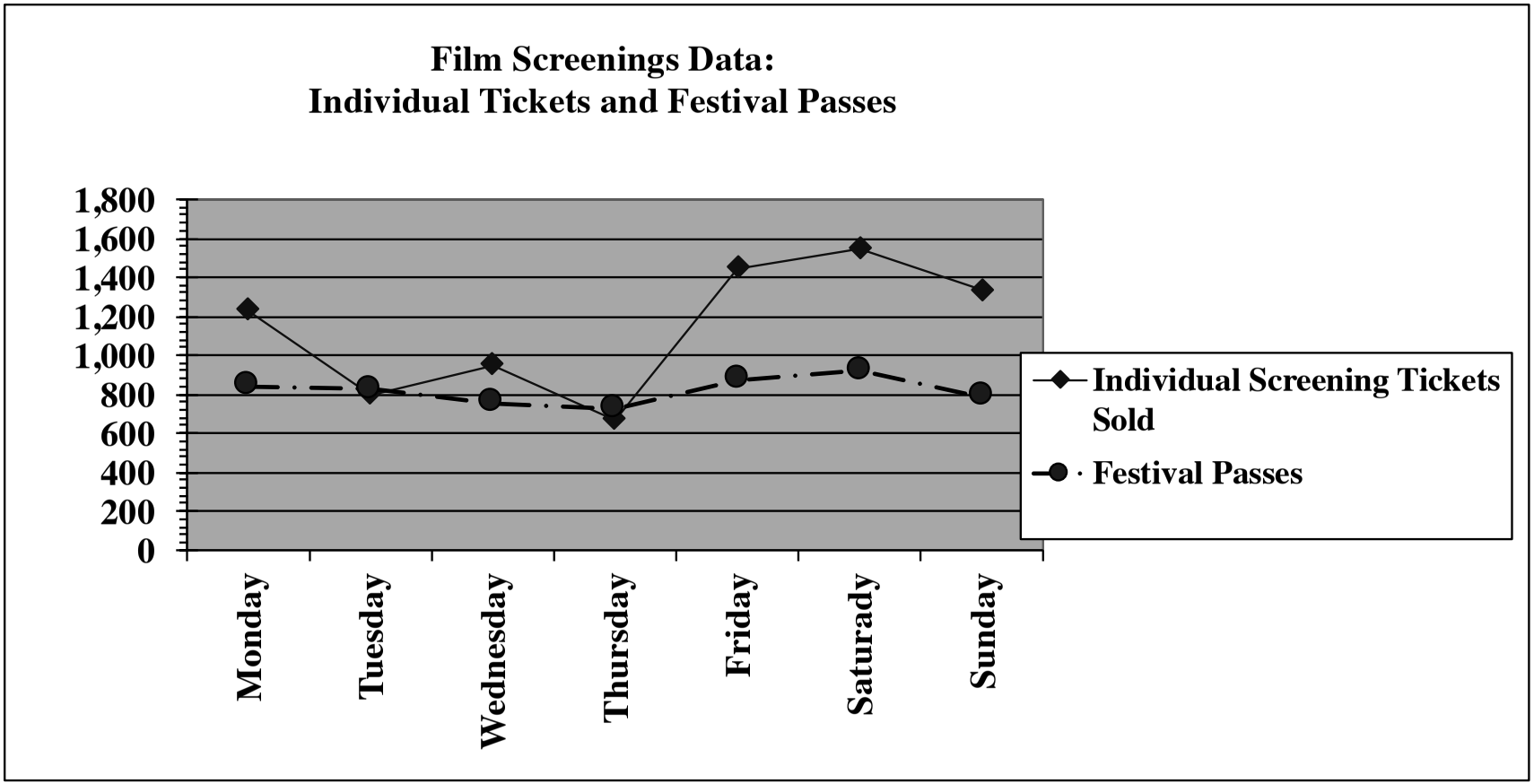
Film Screenings Data:
Individual Tickets and Festival Passes
1,800
1,600
1,400
1,200
1,000
800
600
400
200
0
Monday
Tuesday
Wednesday
Thursday
Friday
Saturady
Sunday
Individual Screening Tickets Sold
Festival Passes

Film Screenings Data: Individual Tickets and Festival Passes

61. What day was the highest number of festival passes used?
    a. Thursday
    b. Monday
    c. Sunday
    d. Saturday

62. How many days of screenings are represented on the graph?
    a. 200
    b. 14
    c. 7
    d. 1,800

63. What does the broken line with circles represent?
    a. Festival Passes
    b. 1,800
    c. Individual Screening Tickets Sold
    d. Day of the Week

64. What day had the lowest number of individual ticket sales?
    a. Wednesday
    b. Monday
    c. Thursday
    d. Sunday

65. How many days did pass holders outnumber ticket buyers?
    a. 0
    b. 2
    c. 4
    d. 6

66. What day had the highest difference between ticket buyers and pass holders?
    a. Tuesday
    b. Friday
    c. Saturday
    d. Sunday

67. What does the x axis represent?
    a. Number of tickets and passes
    b. Festival Passes
    c. Individual Screening Tickets Sold
    d. Days

68. Which day had the lowest combined number of attendees?
    a. Sunday
    b. Thursday
    c. Wednesday
    d. Tuesday

69. How many times did individual tickets pass the 1,000 mark?
    a. 0
    b. 2
    c. 3
    d. 4

70. Which day had the least difference in the number of tickets and passes?
    a. Tuesday
    b. Wednesday
    c. Thursday
    d. Friday

TRUE/FALSE

71. Numbers trended higher for individual tickets during the weekend.

72. There was less variation in daily totals for the individual tickets.

73. There was more than twice as many individual tickets as passes on Monday.

74. The graph indicates that the film festival made more money on individual passes.

75. The graph indicates that individual tickets tend to be used more than passes.

University Interscholastic League

A+ Maps/Graphs/Charts Contest • 2018-2019

5/6 Fall/Winter District

Answer Key

1. A	26. F	51. D
2. C	27. F	52. A
3. D	28. F	53. B
4. C	29. T	54. B
5. D	30. T	55. C
6. D	31. D	56. A
7. C	32. A	57. D
8. C	33. D	58. B
9. A	34. C	59. A
10. C	35. A	60. D
11. D	36. C	61. D
12. A	37. D	62. C
13. C	38. B	63. A
14. B	39. C	64. C
15. A	40. B	65. B
16. A	41. F	66. C
17. B	42. F	67. D
18. C	43. T	68. B
19. D	44. F	69. D
20. A	45. T	70. A
21. B	46. B	71. T
22. C	47. C	72. F
23. D	48. B	73. F
24. D	49. B	74. F
25. A	50. D	75. T

FALL/WINTER DISTRICT 2018-2019

A+ ACADEMICS

University Interscholastic League

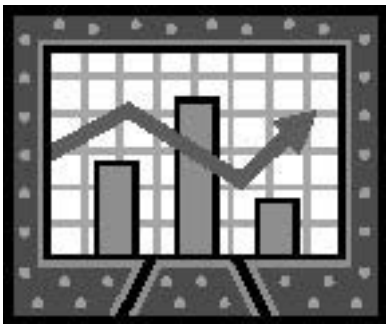

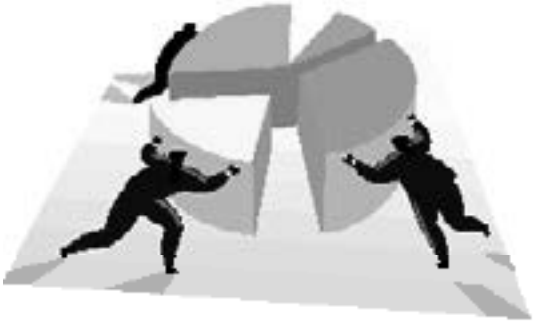

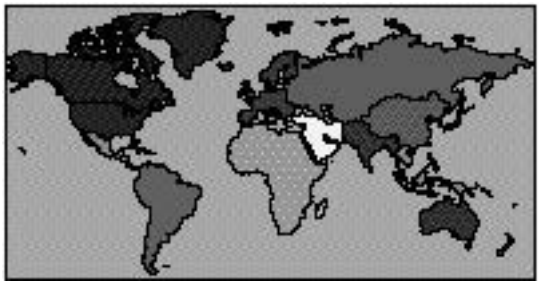

Maps, Graphs & Charts

grades 7 & 8

DO NOT OPEN TEST
UNTIL TOLD TO DO SO

PAGE IS INTENTIONALLY BLANK

Asia

1. The International Date Line runs through what body of water?
    a. Atlantic Ocean
    b. Arctic Ocean
    c. Indian Ocean
    d. Pacific Ocean

2. The Arabian Peninsula is mainly made up of what type of land cover?
    a. cropland
    b. grassland
    c. semidesert and desert
    d. tundra

3. Which of the following countries is not a leader in oil exports?
    a. China
    b. Saudi Arabia
    c. Iraq
    d. Russia

4. The world's coldest continually inhabited settlement is in what country?
    a. Antarctica
    b. China
    c. Iceland
    d. Russia

5. Which of the following cities is not on the Yangtze River?
    a. Chongqing
    b. Hong Kong
    c. Nanjing
    d. Wuhan

6. The Persian Gulf lies between Saudi Arabia and what country?
    a. Iran
    b. Iraq
    c. Oman
    d. Yemen

7. What is the region's most densely populated country?
    a. Indonesia
    b. Malaysia
    c. Japan
    d. Singapore

8. The highest peak on the continent is in what country?
    a. Japan
    b. Nepal
    c. Russia
    d. India

9. Buddhism is a predominant belief in which of the following
    a. China
    b. India
    c. Philippines
    d. Thailand

10. Spratly Island is a territory of what country?
    a. Japan
    b. Russia
    c. Turkey
    D. Disputed

11. Which of the following is the largest urban area in Asia?
    a. Muscat, Oman
    b. Tokyo, Japan
    c. New Delhi, India
    d. Bangkok, Thailand

12. Mount Everest is…
    a. sinking about 5 millimeters per year
    b. sinking about 2 millimeters per year
    c. growing about 5 millimeters per year
    d. growing about 2 millimeters per year

13. Tundra can be found in which of the following countries?
    a. South Korea
    b. Russia
    c. Iran
    d. Taiwan

14. Which of the following cities in Uzbekistan is the largest?
    a. Jizzakh
    b. Muynak
    c. Tashkent
    d. Samarqand

15. Which country's capital is closest to the equator?
    a. Philippines
    b. Maldives
    c. Taiwan
    d. Yemen

Star City Summer Film Festival

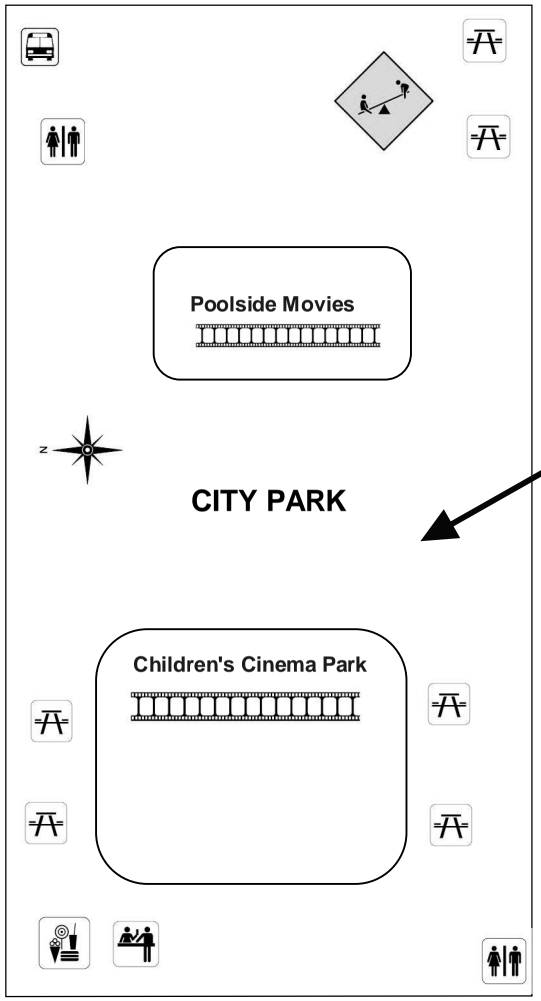

Park Map Detail

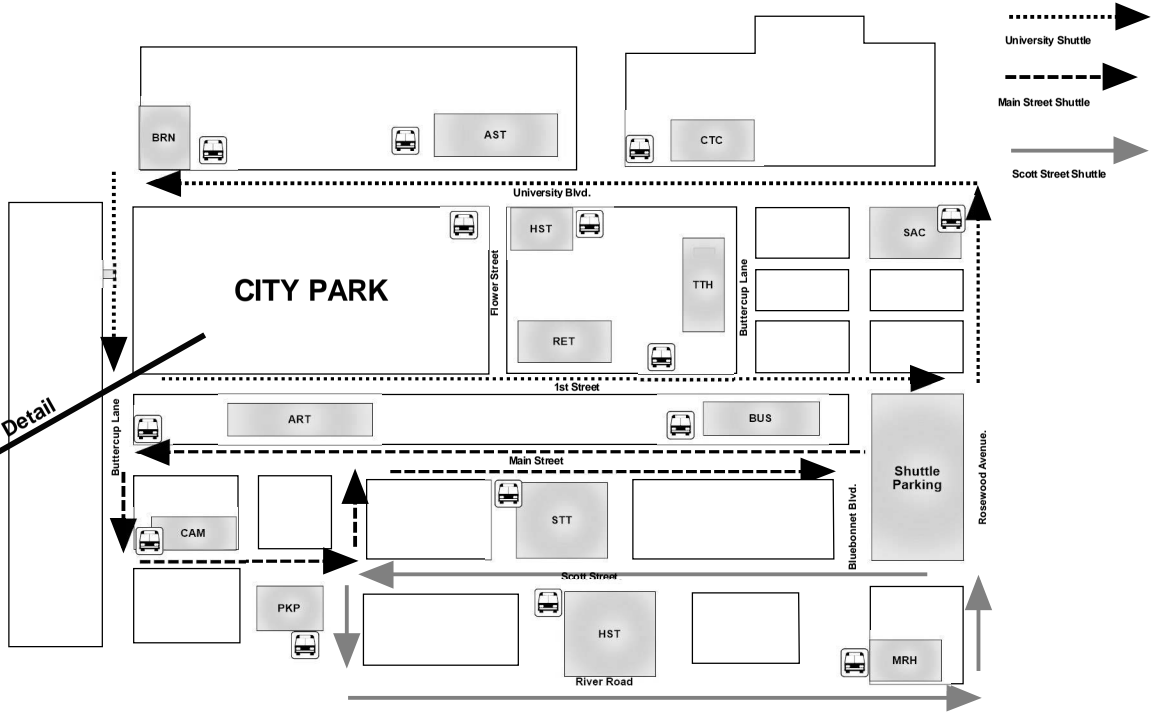

Concessions

Ticket Sales

Picnic Area

Restrooms

Film Festival Shuttle
Shuttle Hours: 11 a.m to 1:00 a.m.

Venues

Art Art House Theatre
AST Astro Hotel
Brn Burn Museum
BUS Business College
CAM Camera Shoppe
CTC City Center
GGL Glover Gallery
HST History Museum
MRH Moore House
PKP Park Plaza
RET Regal Theatre
SAC Summer Art Center
STT Sunset Theatre
TTH Torres Theatre

16. One inch equals how many miles on the map?
    a. 0.25
    b. 0.50
    c. 1.0
    d. not indicated

17. How many bus stops are indicated on the map?
    a. 12
    b. 13
    c. 14
    d. 15

18. How many hours do the shuttles run in a 24-hour period?
    a. 1 hour
    b. 12 hours
    c. 13 hours
    d. 14 hours

19. What do the dotted lines represent?
    a. University Shuttle
    b. Main Street Shuttle
    c. Scott Street Shuttle
    d. Streets

20. Which shuttle runs the furthest south?
    a. University Shuttle
    b. Main Street Shuttle
    c. Scott Street Shuttle
    d. Buttercup Lane

21. How many restrooms are indicated on the insert?
    a. 0
    b. 1
    c. 2
    d. 3

22. Which shuttle services Park Plaza?
    a. University Shuttle
    b. Main Street Shuttle
    c. Scott Street Shuttle
    d. None

23. When boarding the University Shuttle at the shuttle parking area, which of the following stops would mean the longest ride?
    a. Burn Museum
    b. Camera Shoppe
    c. History Museum
    d. City Center

24. Ticket sales can be found in what corner of the park?
    a. northwest
    b. northeast
    c. southwest
    d. southeast

25. Which of the following venues is the furthest east?
    a. Business College
    b. Moore House
    c. Sunset Theatre
    d. Torres Theatre

TRUE/FALSE

26. The Main Street Shuttle runs north to south on Buttercup Lane.

27. The area for Poolside Movies is just south of Regal Theatre.

28. Each shuttle services the same number of venues.

29. There are two picnic areas just west of Children's Cinema Park.

30. The Summer Art Center and Astro Hotel are serviced by the same shuttle.

Torres Theatre: Concession Unit Sales

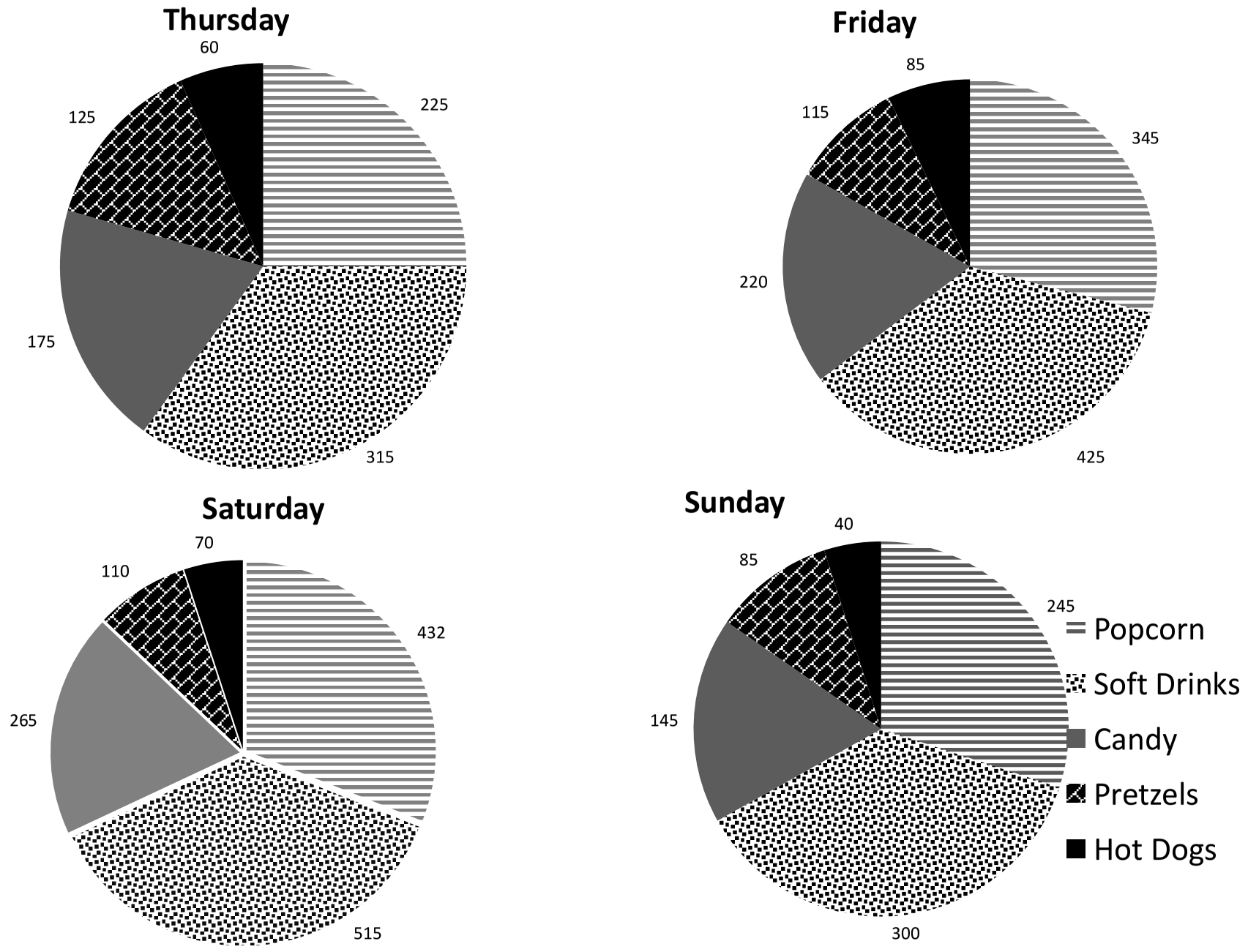

Torres Theatre: Concession Unit Sales

31. How much time is represented on the graph?
    a. 4 days
    b. 5 days
    c. 4 weeks
    d. 5 weeks

32. What do the solid grey areas represent?
    a. Saturday
    b. candy
    c. Sunday
    d. Popcorn

33. Which item had the highest number of sales on Sunday?
    a. popcorn
    b. candy
    c. pretzels
    d. soft drinks

34. How many times did soft drinks outsell popcorn?
    a. 1
    b. 2
    c. 3
    d. 4

35. Which of the following items had the highest sales in a single day?
    a. popcorn
    b. candy
    c. pretzels
    d. hot dogs

36. What day had the lowest amount of sales for soft drinks?
    a. Thursday
    b. Friday
    c. Saturday
    d. Sunday

37. How many days did the number of pretzels sold drop below 100?
    a. 1
    b. 2
    c. 3
    d. 4

38. Which item made the most money for the theatre?
    a. soft drinks
    b. popcorn
    c. candy
    d. not indicated on the chart

39. Which item has the biggest difference between its highest and lowest number of daily sales?
    a. popcorn
    b. candy
    c. pretzels
    d. hot dogs

40. What day had the highest number of sales for all items combined?
    a. Thursday
    b. Friday
    c. Saturday
    d. Sunday

TRUE/FALSE

41. The sales of popcorn and soft drinks peaked on the same day.

42. Soft drinks sell twice as well as candy on every day.

43. Friday saw the highest number of sales for three items.

44. Pretzels had the highest percentage of total sales for Thursday out of all the concession items.

45. Popcorn accounted for 25% of total sales on Thursday.

PAGE IS INTENTIONALLY BLANK

46. Which of the following countries does Australia import the most from?
    a. United States
    b. European Union
    c. Japan
    d. South Korea

47. On the political relief map, one cm equals how many kilometers?
    a. 400
    b. 632
    c. 750
    d. 1000

48. On the political relief map, multi-colored lines in the ocean represent what?
    a. ocean currents
    b. continental boundaries
    c. groups of islands with the same government
    d. areas of dispute

49. What is the vertical exaggeration on the cross section of the elevation map?
    a. 78 to 1
    b. 24 to 1
    c. 470 to 1
    d. 278 to 1

50. The outback covers what percentage of Australia?
    a. 20
    b. 40
    c. 60
    d. 80

51. Which natural resource can be found in New Zealand?
    a. coal
    b. gold
    c. lead
    d. tin

52. Which of the following indigenous people settled in Hawaii?
    a. Aborigines
    b. Melanesians
    c. Micronesians
    d. Polynesians

53. The ethnic composition of New Zealand is mostly what?
    a. Asian
    b. European
    c. Maori
    d. Polynesian

54. Suva is the capital of what country?
    a. Fiji
    b. Kiribati
    c. Palau
    d. Vanuatu

55. What is the population range of Townsville, Australia?
    a. under 1,000
    b. over 50,000
    c. 100,000 to 500,000
    d. over 500,000

56. Which is not of the invasive species found in Australia?
    a. European rabbit
    b. feral pig
    c. kangaroo
    d. sheep

57. What is the elevation of Jaya Peak in New Guinea?
    a. 15,452 feet
    b. 16,503 feet
    c. 18,746 feet
    d. 18,975 feet

58. How far is it from the capital of Tonga to the capital of Samoa?
    a. about 250 miles
    b. about 350 miles
    c. about 450 miles
    d. about 600 miles

59. Norfolk Island is a territory of what country?
    a. Australia
    b. Japan
    c. Indonesia
    d. United States

60. What is the region's most densely populated country?
    a. Australia
    b. Indonesia
    c. Nauru
    d. Vanuatu

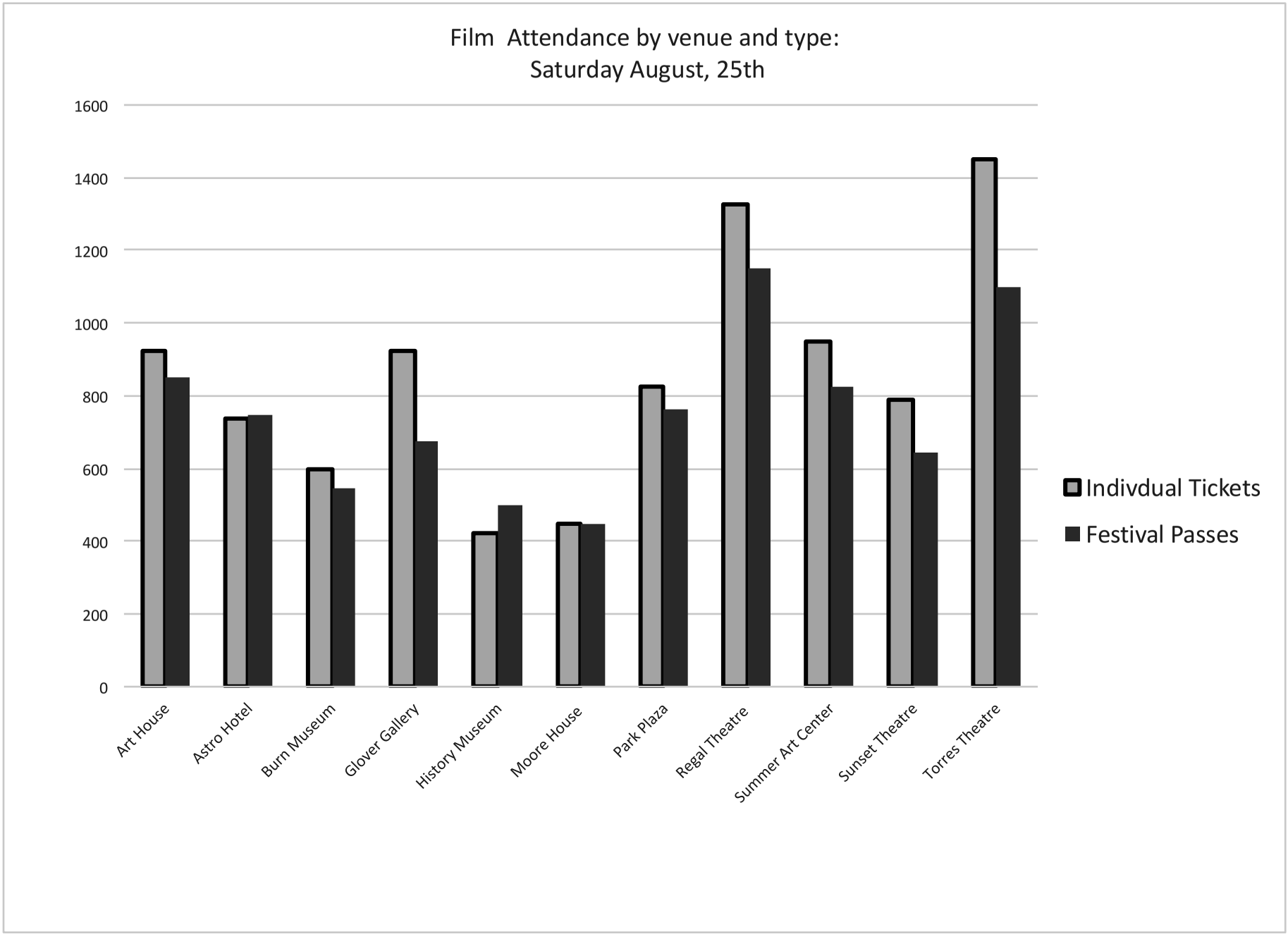
Film Attendance by venue and type:
Saturday August, 25th
1600
1400
1200
1000
800
600
400
200
0
Art House
Astro Hotel
Burn Museum
Glover Gallery
History Museum
Moore House
Park Plaza
Regal Theatre
Summer Art Center
Sunset Theatre
Torres Theatre
Indivdual Tickets
Festival Passes

Film Screenings Attendance

61. What do the darker bars represent?
    a. Individual Tickets
    b. Venue
    c. Festival Passes
    d. Number

62. How much time is represented on the graph?
    a. 11 days
    b. 1 day
    c. 1600 days
    d. 7 days

63. At how many venues did festival passes outpace individual tickets?
    a. 0
    b. 2
    c. 4
    d. 6

64. Which theatre had the lowest number of individual tickets?
    a. Moore House
    b. Torres Theatre
    c. History Museum
    d. Park Plaza

65. How many venues are represented?
    a. 1600
    b. 2
    c. 10
    d. 11

66. Which theatre had the highest difference between individual tickets and festival passes?
    a. Moore House
    b. Glover Galley
    c. Torres Theatre
    d. Regal Theatre

67. What does the x-axis represent?
    a. Number
    b. Individual Tickets
    c. Venues
    d. Festival Passes

68. How many venues had fewer individual tickets than Moore House?
    a. 0
    b. 1
    c. 2
    d. 3

69. Which venue had the highest combined total?
    a. Regal Theatre
    b. Art House
    c. Torres Theatre
    d. Summer Art Center

70. How many theatres had less than 500 in both categories?
    a. 11
    b. 8
    c. 4
    d. 1

TRUE/FALSE

71. Torres Theatre had more than twice as many individual tickets as Art House.

72. Regal Theatre had more individual tickets than the Burn Museum had for both categories.

73. The year the data is collected is indicated on the graph.

74. The two venues with the highest number of passes also had the highest number of individual tickets.

75. The graph indicates that the festival made more money on individual tickets than on the sale of festival passes.

University Interscholastic League

A+ Maps/Graphs/Charts Contest • 2018-2019

7/8 Fall/Winter District

Answer Key

1. D	26. T	51. B
2. C	27. F	52. D
3. A	28. F	53. B
4. D	29. F	54. A
5. B	30. T	55. C
6. A	31. A	56. C
7. D	32. B	57. B
8. B	33. D	58. D
9. D	34. D	59. A
10. D	35. A	60. C
11. B	36. D	61. C
12. C	37. A	62. B
13. B	38. D	63. B
14. C	39. A	64. C
15. B	40. C	65. D
16. D	41. T	66. C
17. C	42. F	67. C
18. D	43. F	68. B
19. A	44. F	69. C
20. C	45. T	70. D
21. C	46. B	71. F
22. C	47. A	72. T
23. A	48. C	73. F
24. A	49. A	74. T
25. B	50. D	75. T

SPRING DISTRICT 2018-2019

A+ ACADEMICS

University Interscholastic League

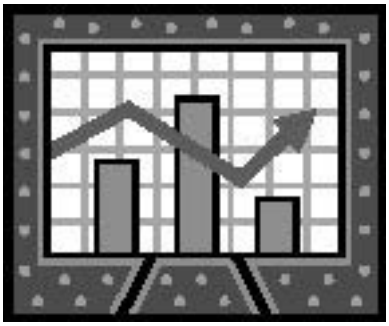

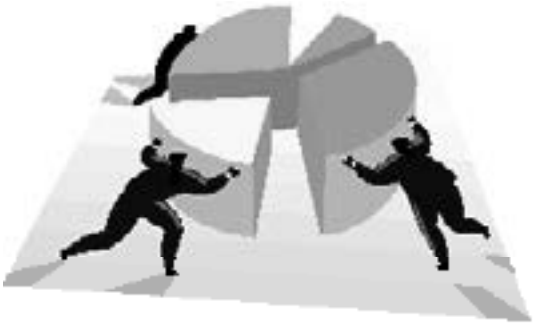

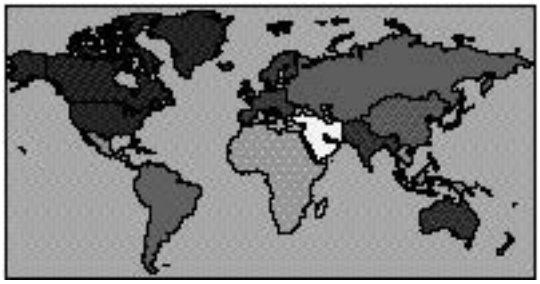

Maps, Graphs & Charts

grades 5 & 6

DO NOT OPEN TEST
UNTIL TOLD TO DO SO

This page is intentionally blank.

Asia Political Relief Map

1. Which country's capital can be found at 14.5995° N, 120.9842° E?
   a. Manila, Philippines
   b. Muscat, Oman
   c. Pyongyang, North Korea
   d. Tehran, Iran

2. Which of the following forms part of the border between Uzbekistan and Turkmenistan?
   a. Amu Darya River
   b. Caspian Sea
   c. Syr Darya River
   d. Zagros Mountains

3. What would a blue and white-checkered line on the map indicate?
   a. canal
   b. mountain peak
   c. river
   d. waterfall

4. The largest lake on the continent can be found on the northern border of what country?
   a. Iran
   b. Japan
   c. Nepal
   d. United Arab Emirates

5. Which of the following cities has the largest population?
   a. Aden, Yemen
   b. Aral, Kazakhstan
   c. Barnaul, Russia
   d. Mandalay, Myanmar

6. How many miles is it between the capitals of Laos and Vietnam?
   a. about 150 c. about 450
   b. about 300 d. about 600

7. The Zagros Mountains are found in what country?
   a. China c. Iran
   b. India d. Russia

8. Which city with a population of over one million is furthest East?
   a. Atyrau, Kazakhstan
   b. Delhi, India
   c. Harbin, China
   d. Mecca, Saudi Arabia

9. The International Date Line runs through what body of water?
   a. Bering Sea c. Java Sea
   b. Black Sea d. Persian Gulf

10. The Kuril Islands are part of what country?
    a. India
    b. Japan
    c. Russia
    d. Yemen

11. What does the red dotted line on the border of China indicate?
    a. continental boundary
    b. disputed or undefined boundary
    c. international boundary
    d. state or province boundary

12. Which country does not have shores on the Caspian Sea?
    a. Azerbaijan
    b. Iran
    c. Kazakhstan
    d. Turkey

13. The Red Sea separates Asia from what other continent?
    a. Africa c. Arctic
    b. Australia d. Europe

14. Which country capital is closest to the Persian Gulf?
    a. Damascus, Syria
    b. Muscat, Oman
    c. Sanaa, Yemen
    d. Astana, Kazakhstan

15. Which country has territory south of the Equator?
    a. China
    b. Japan
    c. Indonesia
    d. Russia

Sunny Days Music Festival

Gates Open *Daily* : 11 a.m.

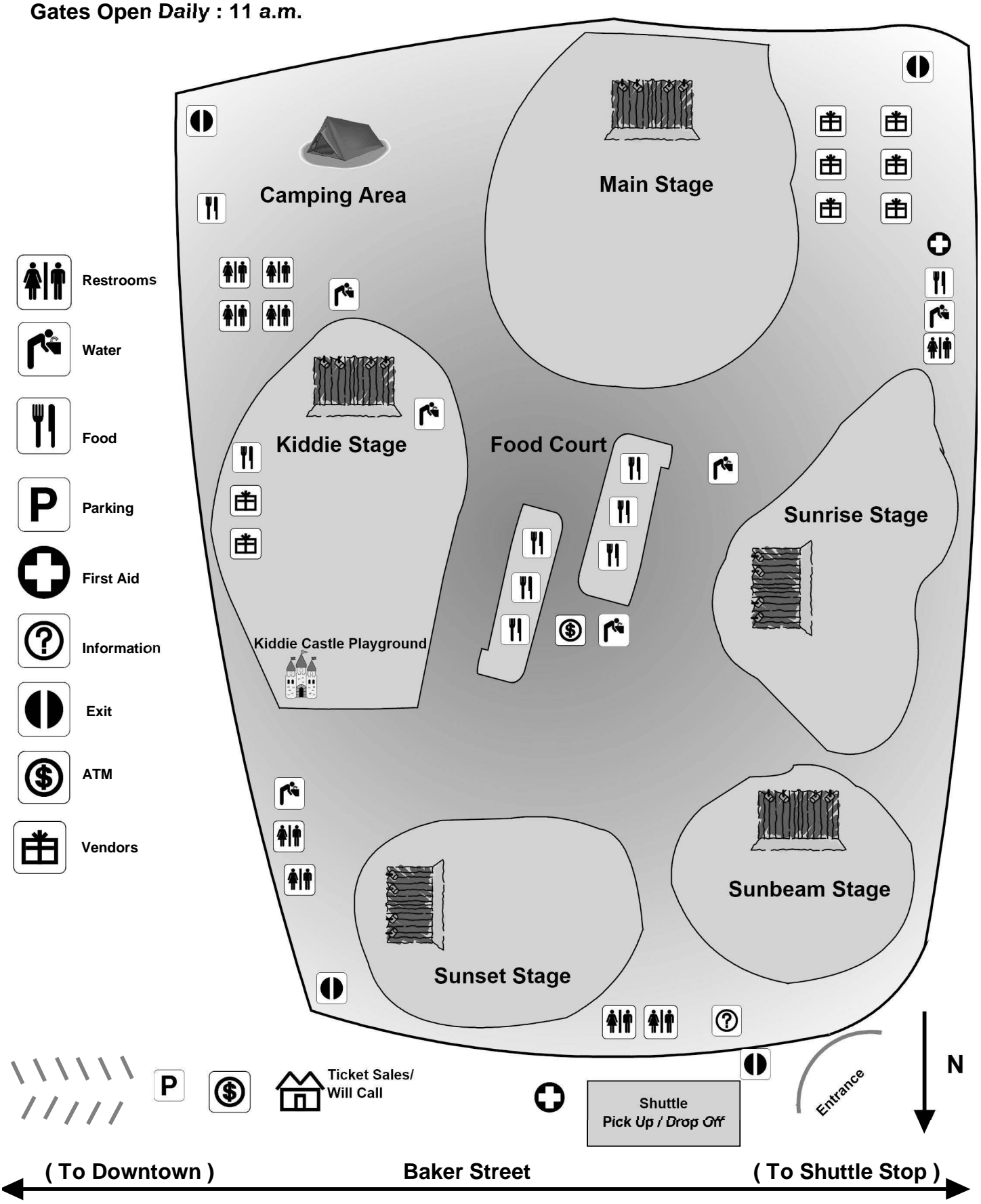

Sunny Days Music Festival

16. What part of the map can the entrance be found?
    a. southwest
    b. northwest
    c. southeast

17. How many exits are indicated on the map?
    a. one
    b. two
    c. three
    d. four

18. What does the symbol with a dollar sign represent?
    a. food
    b. ticket sales
    c. ATM
    d. vendor

19. To go downtown, what direction would you go on Baker Street?
    a. south
    b. north
    c. east
    d. west

20. How many parking areas are indicated on the map?
    a. one
    b. two
    c. three
    d. zero

21. What is the scale of the map?
    a. one inch equals 1/4 mile
    b. one inch equals 1/2 mile
    c. one inch equals 1/3 mile
    d. not indicated

22. How many vendors are northeast of the Main Stage?
    a. 2
    b. 4
    c. 6
    d. 8

23. Which stage is nearest the entrance?
    a. Main Stage
    b. Kiddie Stage
    c. Sunbeam Stage
    d. Sunrise Stage

24. What time do the gates open?
    a. 10 a.m.
    b. 11 a.m.
    c. noon
    d. they remain open

25. Which of the following cannot be found in the Kiddie Stage area?
    a. food
    b. vendors
    c. first aid
    d. stage

TRUE/FALSE

26. Most of the food stalls are near the center of the map.

27. The shuttle drop off is closer to the entrance than the parking lot.

28. ATMs can be found outside and inside the entrance.

29. The Kiddie Stage is north of the Kiddie Castle Playground.

30. All food is sold in the food court.

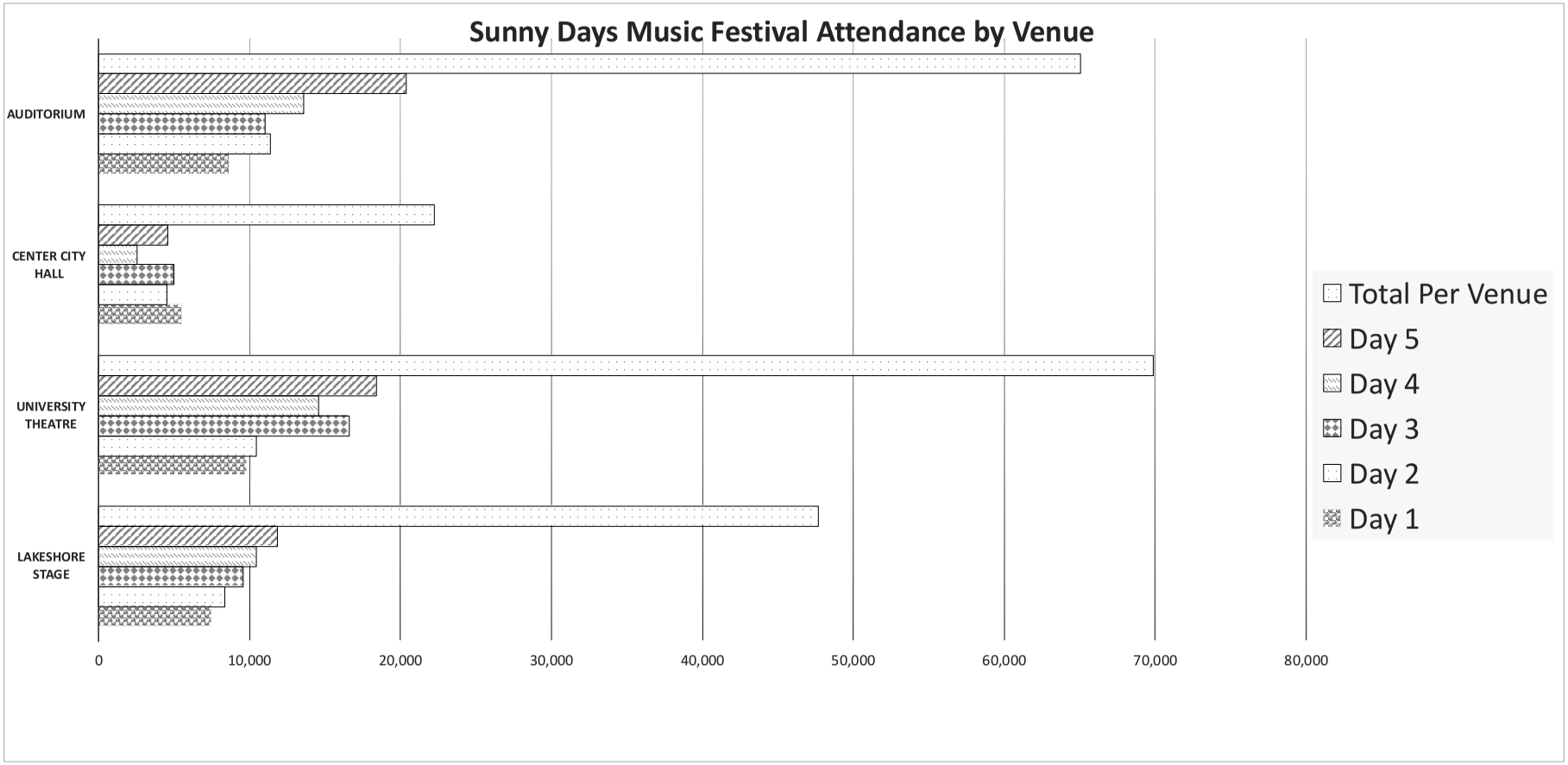
Sunny Days Music Festival Attendance by Venue
AUDITORIUM
CENTER CITY HALL
UNIVERSITY THEATRE
LAKESHORE STAGE
0
10,000
20,000
30,000
40,000
50,000
60,000
70,000
80,000
Total Per Venue
Day 5
Day 4
Day 3
Day 2
Day 1

Sunny Music Fest Attendance

31. How many venues are represented on the graph?
    a. 3
    b. 4
    c. 5
    d. 6

32. How many days are represented on the graph?
    a. 3
    b. 4
    c. 5
    d. 6

33. What does the bar with the diamond shapes represent?
    a. University Theatre
    b. Lakeshore Stage
    c. day 2
    d. day 3

34. Which venue had the highest combined attendance?
    a. Auditorium
    b. University Theatre
    c. Lakeshore Stage
    d. Center City Hall

35. Which venue saw an increase in attendance every day?
    a. Auditorium
    b. University Theatre
    c. Lakeshore Stage
    d. Center City Hall

36. What day saw the lowest attendance at University Theatre?
    a. day 1
    b. day 2
    c. day 3
    d. day 4

37. How many times did Center City Hall have a higher attendance number than any other venue?
    a. 0
    b. 1
    c. 2
    d. 3

38. How many days did University Theatre have a higher attendance than Auditorium?
    a. 0
    b. 1
    c. 2
    d. 3

39. Which day had the lowest overall attendance?
    a. day 1
    b. day 2
    c. day 3
    d. day 4

40. Which venue had the highest jump in attendance from the previous day?
    a. Auditorium
    b. University Theatre
    c. Lakeshore Stage
    d. Center City Hall

TRUE/FALSE

41. Lakeshore Stage had more than double the attendance of Center City Hall.

42. Day 1 and day 2 had similar overall attendance.

43. Lakeshore is the only location that had an increase in attendance every day.

44. The graph shows the percentage of repeat attendees for different days.

45. Overall attendance for the festival exceeded 175,000.

This page is intentionally blank.

Middle America Land Cover and Elevation Maps

46. The Yucatan Peninsula is part of what country?
    a. Cuba
    b. Mexico
    c. Nicaragua
    d. Panama

47. The pink lines on the two maps indicate what?
    a. area of dispute
    b. continental boundary
    c. international boundary
    d. Equator

48. The cross section displays points at which longitude?
    a. 45° W
    b. 85° W
    c. 45° E
    d. 85° E

49. Which of the following land cover types is most common in Cuba?
    a. cropland
    b. semi-desert
    c. tropical rain forest
    d. tundra

50. Pico de Orizaba is how many feet high?
    a. 16,405
    b. 17,405
    c. 18,405
    d. 19,405

51. What large city can be found on the border of Mexico and the United States?
    a. Guadalajara
    b. Mexico City
    c. Monterrey
    d. Tijuana

52. How far is it from Havana, Cuba to Kingston, Jamaica?
    a. about 200 miles
    b. about 300 miles
    c. about 400 miles
    d. about 500 miles

53. Which city is at the highest elevation?
    a. Guadalajara
    b. Havana
    c. Monterrey
    d. Tijuana

54. Puerto Rico is a territory of what country?
    a. Cuba
    b. Mexico
    c. Nicaragua
    d. United States

55. On the cross-section, one inch equals how many miles?
    a. 280 c. 442
    b. 285 d. 450

56. What is the scale of the elevation map?
    a. 1 to 46
    b. 1 to 442
    c. 1 to 280
    d. 1 to 28 million

57. The Gulf of California has shores on what country?
    a. Cuba
    b. Mexico
    c. Nicaragua
    d. United States

58. What do the tan areas north of Mexico and South of Panama represent?
    a. desert area
    b. elevations between 300 to 600 feet
    c. cropland
    d. land beyond the subject area

59. What river forms the boundary between two countries?
    a. Lerma River
    b. Balsas River
    c. Rio Grande
    d. Fuerte River

60.

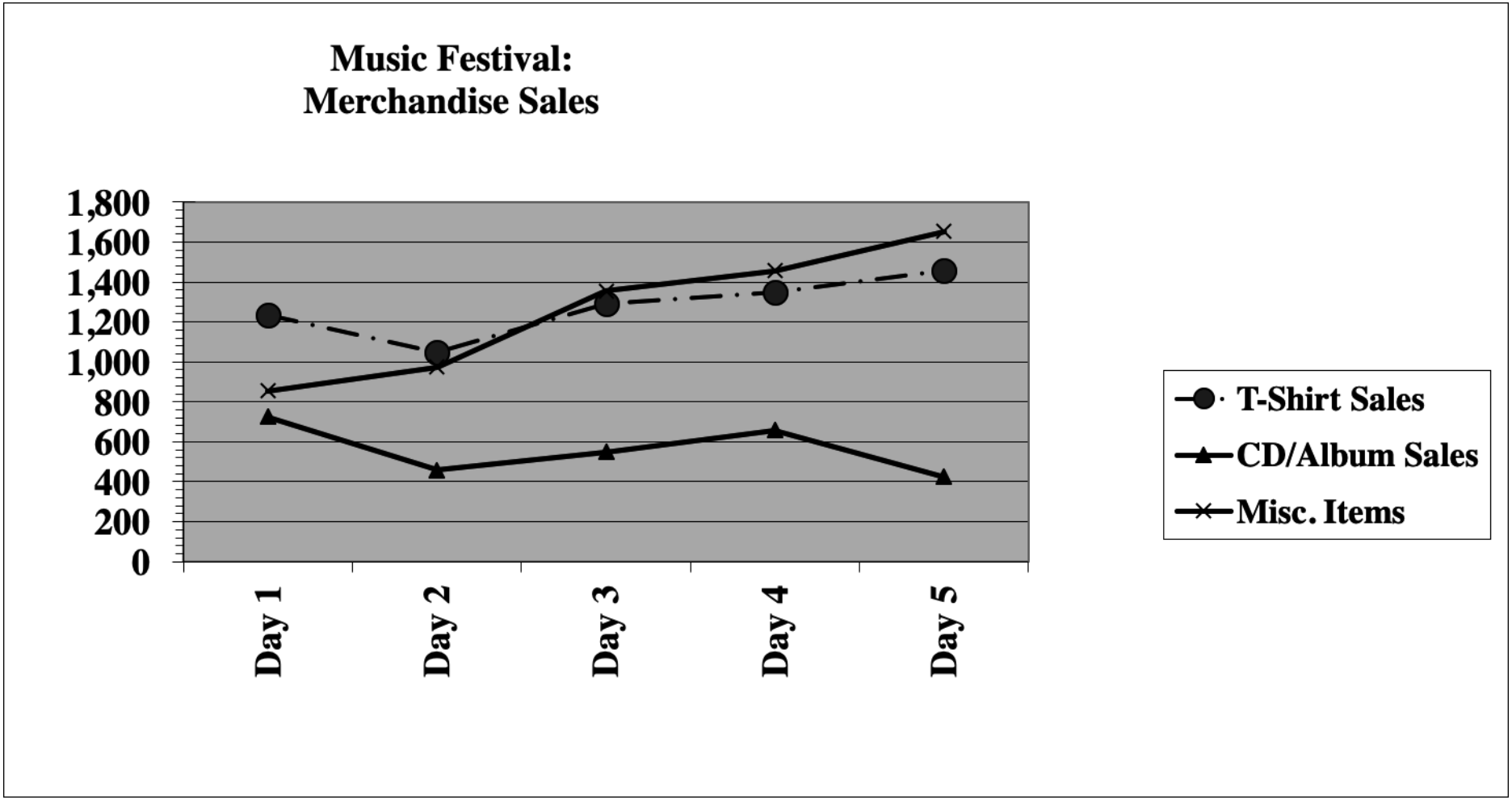

What does the white box on the elevation map indicate?
    a. international boundary
    b. territorial boundary
    c. state or province boundary
    d. area shown on the cross-section

Music Festival:
Merchandise Sales
1,800
1,600
1,400
1,200
1,000
800
600
400
200
0
Day 1
Day 2
Day 3
Day 4
Day 5
T-Shirt Sales
CD/Album Sales
Misc. Items

Music Festival Merchandise Sales

61. How many categories of items are shown on the chart?
    a. one
    b. two
    c. three
    d. four

62. What does the x axis represent?
    a. merchandise sales
    b. t-shirt sales
    c. CD/Album Sales
    d. days

63. What does the line with x marks represent?
    a. t-shirt sales
    b. CD/Album sales
    c. Misc. items

64. Which item had its highest sales on Day 1?
    a. t-shirts
    b. CD/Album sales
    c. Misc. items

65. Which day had the highest amount of combined sales?
    a. Day 1
    b. Day 2
    c. Day 3
    d. Day 4
    e. Day 5

66. Which item had the highest jump in sales from the previous day?
    a. t-shirts
    b. CDs/Albums
    c. Misc. items

67. Which item had the fewest overall sales?
    a. t-shirts
    b. CDs/Albums
    c. Misc. items

68. How many times did miscellaneous items outsell t-shirts?
    a. one time
    b. two times
    c. three times
    d. four times

69. How many days did CD/Album sales go over 600?
    a. 0 days
    b. 2 days
    c. 3 days
    d. 4 days

70. What does the line with the triangles represent?
    a. T-shirt sales
    b. CD/Album sales
    c. Misc. item sales

TRUE/FALSE

71. The only decline in t-shirt sales came on day 2.

72. Every item had at least one day of decrease in sales.

73. Day 5 had the highest amount of sales for all items.

74. T-shirts always sold more than twice the amount of albums/CDs.

75. The graph indicates that as attendance increases, all item sales also increase.

University Interscholastic League
A+ Maps/Graphs/Charts Contest • 2018-2019
5/6 Spring District
Answer Key

1. A	26. T	51. D
2. A	27. T	52. D
3. A	28. T	53. C
4. A	29. F	54. D
5. D	30. F	55. D
6. B	31. B	56. D
7. C	32. C	57. B
8. C	33. D	58. D
9. A	34. B	59. C
10. C	35. C	60. D
11. B	36. A	61. C
12. D	37. A	62. D
13. A	38. D	63. C
14. B	39. A	64. A
15. C	40. A	65. E
16. B	41. T	66. C
17. D	42. T	67. B
18. C	43. T	68. C
19. C	44. F	69. B
20. A	45. T	70. B
21. D	46. B	71. T
22. A	47. C	72. F
23. C	48. B	73. F
24. B	49. A	74. F
25. C	50. C	75. F

SPRING DISTRICT 2018-2019

A+ ACADEMICS

University Interscholastic League

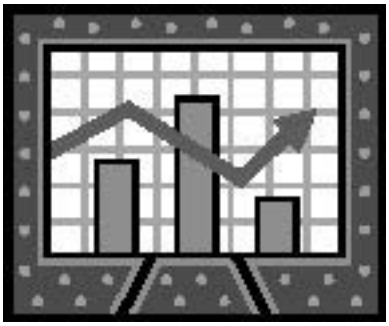

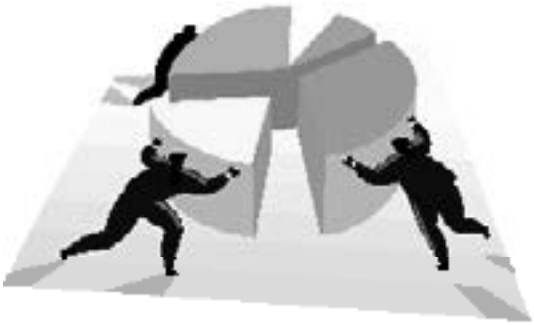

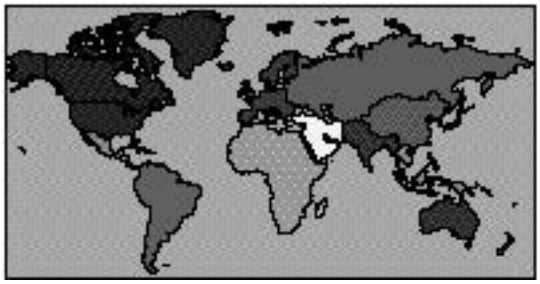

Maps, Graphs & Charts

grades 7 & 8

DO NOT OPEN TEST
UNTIL TOLD TO DO SO

This page is intentionally blank.

Africa

1. How many miles does an inch equal on the Political Relief Map of Southern Africa?
   a. 423 miles
   b. 600 miles
   c. 730 miles
   d. 820 miles

2. The land cover of the Congo Basin is mostly of what type?
   a. cropland
   b. desert
   c. tropical rain forest
   d. tundra

3. How many miles is it from the capital of Uganda to the capital of Somalia?
   a. about 500 miles
   b. about 700 miles
   c. about 900 miles
   d. about 1,100 miles

4. What is the main metal in the country of Nigeria?
   a. oil
   b. copper
   c. nickel
   d. tin

5. The largest country by population is in what area of the continent?
   a. eastern
   b. northern
   c. southern
   d. western

6. What is the highest elevation in the country of Chad?
   a. over 10,000 feet
   b. 5,000 to 10,000 feet
   c. 2,000 to 5,000 feet
   d. 1,000 to 2,000 feet

7. Which country does the Niger river not run through?
   a. Mali
   b. Egypt
   c. Niger
   d. Nigeria

8. The Great Rift Valley runs through which country?
   a. Angola
   b. Gabon
   c. Mozambique
   d. Niger

9. What is the main climate type found on Madagascar?
   a. desert
   b. savanna
   c. steppe
   d. tropical rain forest

10. How many capitals does the nation of South Africa have?
    a. 0
    b. 1
    c. 2
    d. 3

11. What is the dominant land use in Angola?
    a. commercial farming
    b. forestry
    c. nomadic herding
    d. subsistence farming

12. What capital is just north of the largest lake on the continent?
    a. Cairo, Egypt
    b. Bamako, Mali
    c. Kampala, Uganda
    d. Cape Town, South Africa

13. What percentage of the labor force in Niger is involved in agriculture?
    a. 50%
    b. 75%
    c. 80%
    d. 90%

14. Which of the following has the highest population growth?
    a. Ethiopia
    b. Niger
    c. South Africa
    d. the world

15. The longest continental mountain range crosses which country?
    a. Angola
    b. Congo
    c. Morocco
    d. Niger

Sunny Days Music Festival
Festival Park
New Haven, New York
August 10-12, 2018

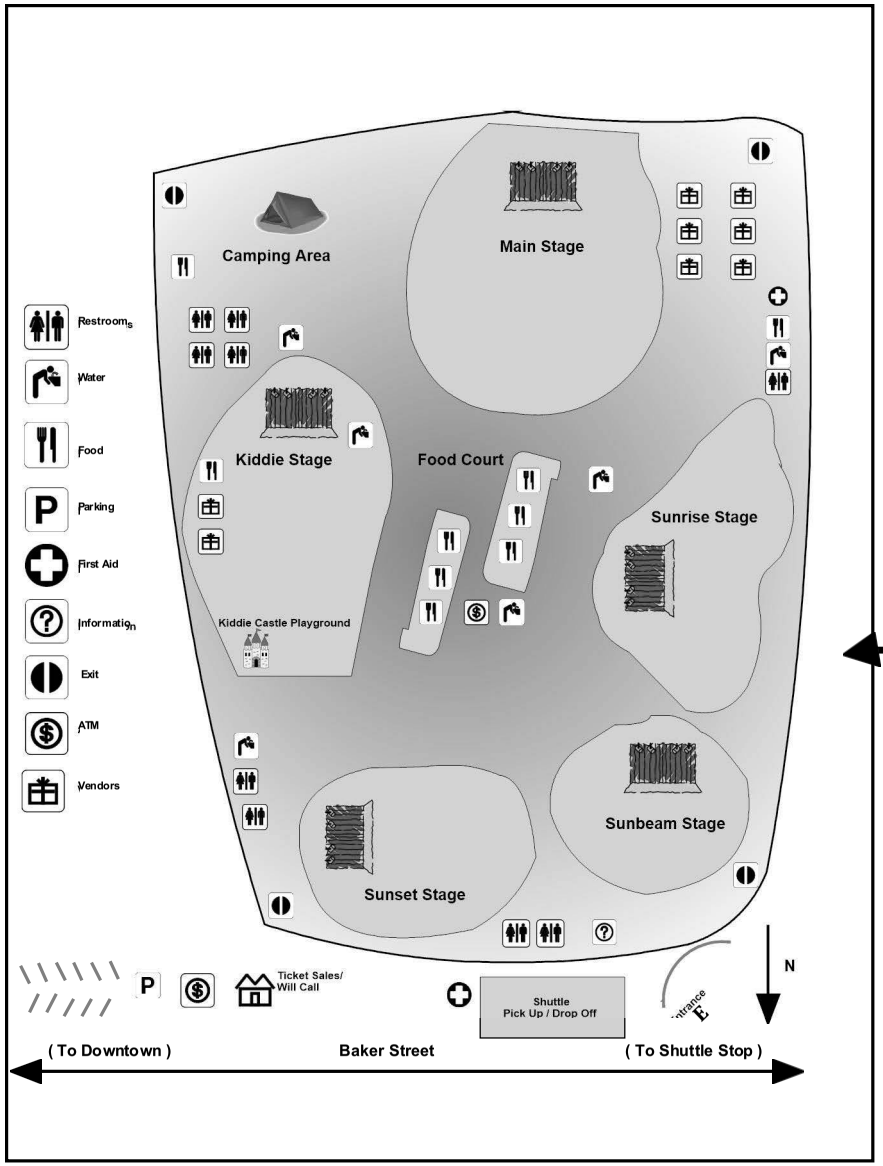

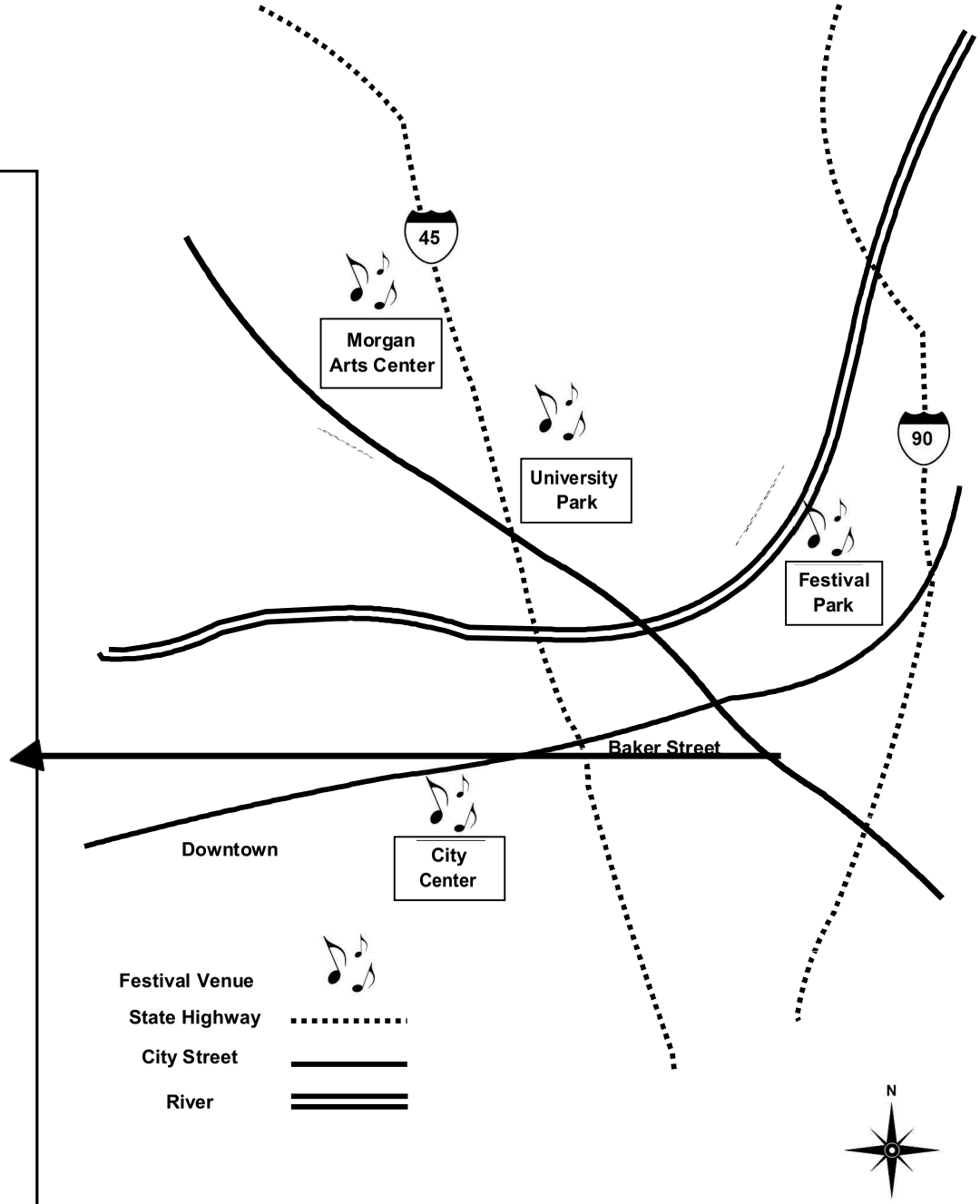

Sunny Days Music Festival Map

16. How many festival venues are indicated on the map?
    a. 1
    b. 2
    c. 3
    d. 4

17. What do the gift box icons represent?
    a. Christmas
    b. birthday gifts
    c. vendors
    d. not indicated

18. What is the scale of the insert compared to the other map?
    a. 4 to 1
    b. 10 to 1
    c. 20 to 1
    d. not indicated

19. What does the dotted line represent?
    a. state highway
    b. city street
    c. river
    d. parking area

20. Which venue is the furthest south?
    a. City Center
    b. Festival Park
    c. Morgan Art Center
    d. University Park

21. Where in Festival Park is the camping area located?
    a. northeast corner
    b. northwest corner
    c. southeast corner
    d. southwest corner

22. How many First Aid stations are shown on the map?
    a. 1
    b. 2
    c. 3
    d. 4

23. The insert shows details for what venue?
    a. City Center
    b. Festival Park
    c. Morgan Art Center
    d. University Park

24. Which stage area is just north of the camping area?
    a. Sunrise Stage
    b. Main Stage
    c. Kiddie Stage
    d. none

25. How many venues can be found along I45?
    a. 1
    b. 2
    c. 3
    d. 4

TRUE/FALSE

26. The festival takes place the last week in August.

27. There are more venues south of Baker Street than north of it.

28. On-site parking for Festival Park is on the northeast side.

29. There is an exit near each corner of Festival Park.

30. There are more vendors than restrooms in Festival Park.

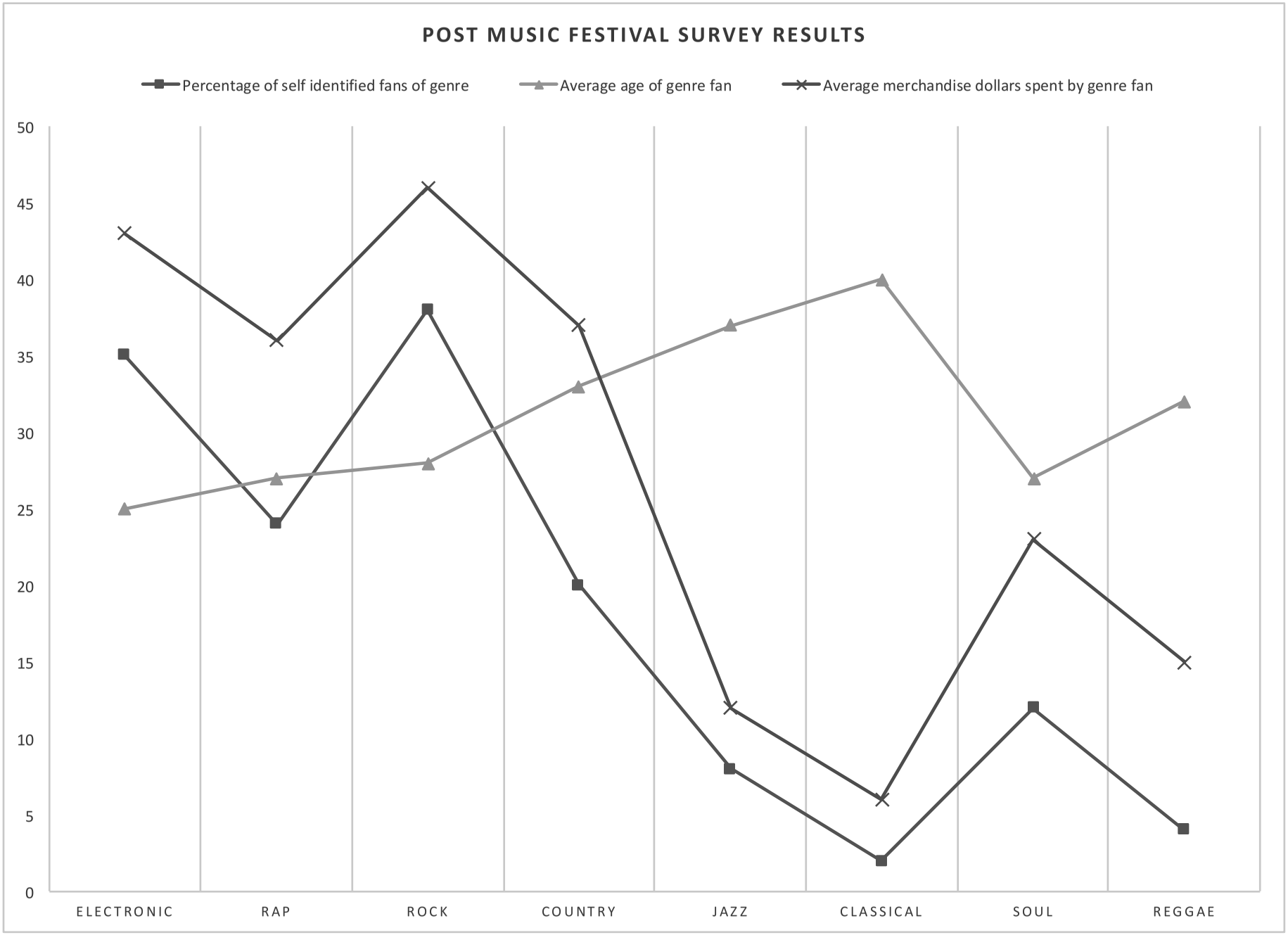
POST MUSIC FESTIVAL SURVEY RESULTS
Percentage of self identified fans of genre
Average age of genre fan
Average merchandise dollars spent by genre fan
50
45
40
35
30
25
20
15
10
5
0
ELECTRONIC
RAP
ROCK
COUNTRY
JAZZ
CLASSICAL
SOUL
REGGAE

Music Festival Survey

31. What does the line with triangles represent?
    a. genres
    b. average age of genre fan
    c. average amount of dollars spent on merchandise
    d. percentage of fans interested in a particular genre

32. What genre had the highest percentage of self-identified fans?
    a. rock
    b. rap
    c. country
    d. jazz

33. Which genre's fans spent the most on average?
    a. electronic
    b. rap
    c. country
    d. rock

34. Which genre's fans had the lowest average age?
    a. jazz
    b. classical
    c. soul
    d. reggae

35. How many people took part in the survey?
    a. under 100
    b. 100
    c. over 100
    d. not indicated

36. How many genres of music are represented on the graph?
    a. 3
    b. 5
    c. 8
    d. 11

37. How many genres had an average fan age above 30?
    a. 2
    b. 4
    c. 6
    d. 0

38. Which genre with an average fan age over 30 had the highest percentage of self-identified fans?
    a. electronic
    b. rock
    c. classical
    d. rap

39. How many genres had a percentage of self-identified fans above 30%?
    a. 2
    b. 4
    c. 6
    d. 0

40. Which of the following is not represented by the y axis?
    a. age
    b. dollars
    c. attendance in thousands
    d. percentage of fans

TRUE/FALSE

41. The fans of the genre with the oldest average age spent the least money on merchandise.

42. More people are country music fans than soul music fans.

43. The survey was taken after a music festival.

44. The x-axis is ordered from highest genre fan percentage to lowest.

45. Rap fans spent more on merchandise per person than electronic fans.

This page is intentionally blank.

Asia

46. How many of the world's tallest 100 peaks are in Asia?
    a. 10
    b. 40
    c. 80
    d. 100

47. Balqash, Kazakhstan is on the north shore of what body of water?
    a. Caspian Sea
    b. Lake Balkhash
    c. Aral Sea
    d. Arabian Sea

48. The Himalayas are in what area of China?
    a. eastern border
    b. western border
    c. northern border
    d. southern border

49. What do purple areas of the elevation map indicate?
    a. elevation of over 6,000 meters
    b. an elevation range of 3,000 to 6,000 meters
    c. an elevation range of 1,500 to 3,000 meters
    d. an elevation range of 600 to 1,500 meters

50. What capital city can be found below the equator at about 107°E?
    a. Vientiane, Laos
    b. Jakarta, Indonesia
    c. Manila, Philippines
    d. Tokyo, Japan

51. How many types of land cover are shown on the Land Cover Map?
    a. 6
    b. 7
    c. 8
    d. 9

52. Which of the following countries gets the most precipitation?
    a. Iran
    b. Saudi Arabia
    c. Thailand
    d. Afghanistan

53. Gaza is officially part of what country?
    a. Jordan
    b. Israel
    c. Syria
    d. none

54. The area of the continent known as "the cold desert" can be found in what country?
    a. Yemen
    b. Russia
    c. India
    d. Oman

55. Russian territory cannot be found on which regional map?
    a. Southwestern Asia
    b. Central Asia
    c. Eastern Asia
    d. Russian territories noted on all maps

56. Which country is not an OPEC member?
    a. Algeria
    b. Libya
    c. Nigeria
    d. Russia

57. Which of the following Indian cities has the largest population?
    a. Bangalore
    b. Meerut
    c. Patna
    d. Vijayawada

58. China exports the least amount of goods to which country?
    a. Japan
    b. United States
    c. Hong Kong
    d. All others

59. Which country has the highest GDP?
    a. India
    b. Japan
    c. South Korea
    d. Indonesia

60. The longest river on the continent is in what country?
    a. China
    b. India
    c. Japan
    d. Russia

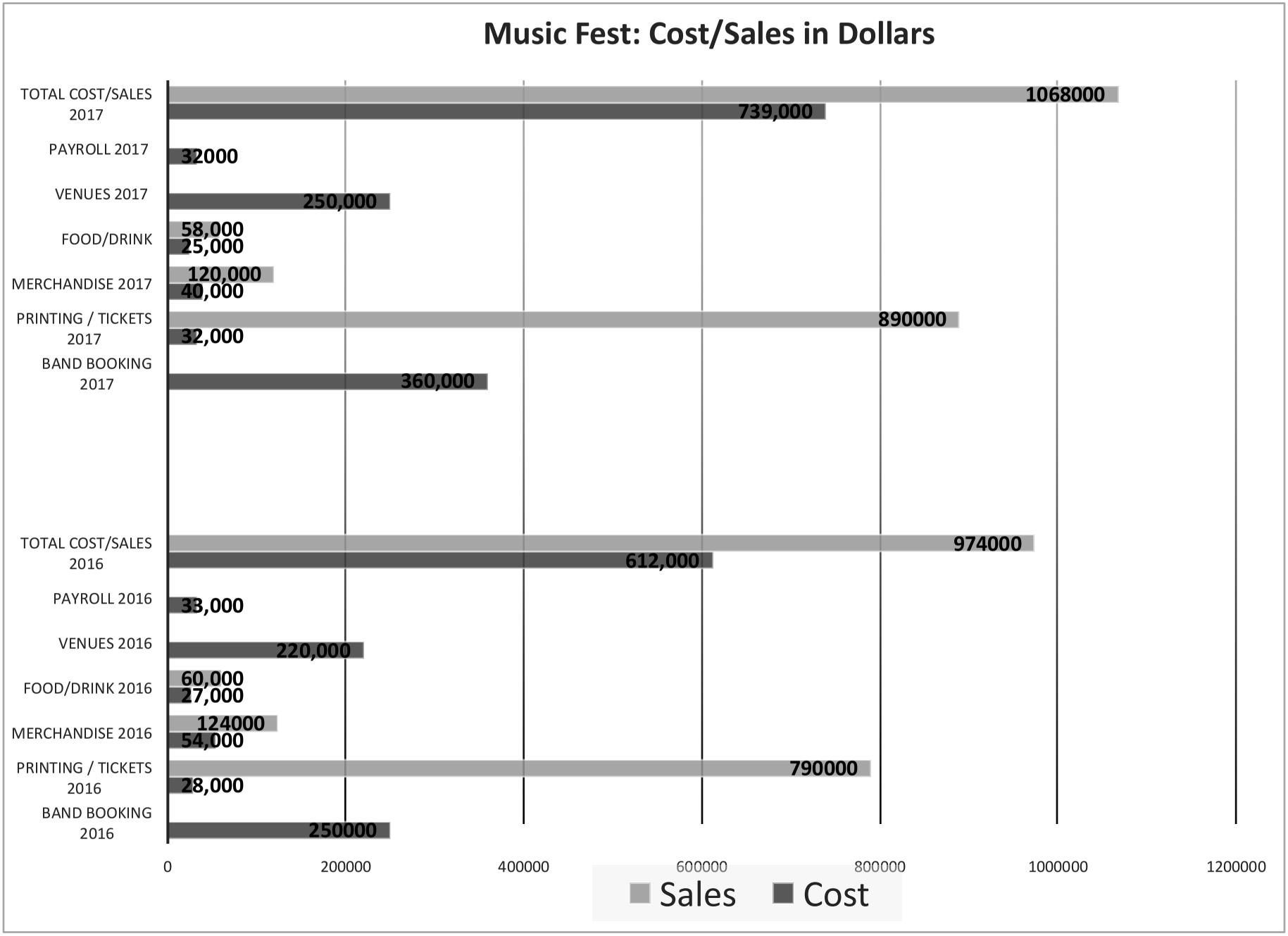
Music Fest: Cost/Sales in Dollars
TOTAL COST/SALES 2017
1068000
739,000
PAYROLL 2017
32000
VENUES 2017
250,000
FOOD/DRINK
58,000
25,000
MERCHANDISE 2017
120,000
40,000
PRINTING / TICKETS 2017
890000
32,000
BAND BOOKING 2017
360,000
TOTAL COST/SALES 2016
974000
612,000
PAYROLL 2016
33,000
VENUES 2016
220,000
FOOD/DRINK 2016
60,000
27,000
MERCHANDISE 2016
124000
54,000
PRINTING / TICKETS 2016
790000
28,000
BAND BOOKING 2016
250000
0
200000
400000
600000
800000
1000000
1200000
Sales
Cost

Music Festival Merchandise Sales

61. What years are represented on the graph?
    a. 2016, 2017
    b. 2008, 2009
    c. 2010, 2011
    d. 2012, 2013

62. What do the darker bars represent?
    a. sales
    b. number of bands
    c. costs
    d. number of venues

63. What was the single biggest expense in 2016??
    a. band bookings
    b. merchandise
    c. food/drink
    d. venues

64. Which year had higher sales in Food/Drink?
    a. 2017
    b. 2016
    c. 2008
    d. 2011

65. Which year had a higher total of sales?
    a. 2017
    b. 2016
    c. 2008
    d. 2009

66. The cost went down in how many categories in 2017?
    a. 1
    b. 4
    c. 3
    d. 2

67. Which year had higher profits for merchandise?
    a. 2008
    b. 2011
    c. 2016
    d. 2017

68. How many separate (not counting annual totals) cost categories are there?
    a. 2
    b. 4
    c. 6
    d. 5

69. Besides ticket sales, what category had the next highest amount of sales for 2017?
    a. venues
    b. merchandise
    c. band booking
    d. food/drink

70. How much more did the venues cost in 2017?
    a. $30,000
    b. $33,000
    c. $6,000
    d. $20,000

TRUE/FALSE

71. Merchandise sales had a higher sales total in 2016.

72. The cost for booking bands doubled in 2017.

73. Venue sales increased by 30,000 from 2016 to 2017.

74. Merchandise had higher sales than Food/Drink sales in both years.

75. The x axis provides sales and cost information in dollars.

University Interscholastic League
A+ Maps/Graphs/Charts Contest • 2018-2019
7/8 Spring District
Answer Key

1. A	26. F	51. C
2. C	27. F	52. C
3. C	28. T	53. D
4. D	29. T	54. B
5. D	30. F	55. D
6. A	31. B	56. D
7. B	32. A	57. A
8. C	33. D	58. A
9. B	34. C	59. B
10. D	35. D	60. A
11. D	36. C	61. A
12. C	37. B	62. C
13. D	38. B	63. A
14. B	39. A	64. B
15. C	40. C	65. A
16. D	41. T	66. C
17. C	42. T	67. D
18. D	43. T	68. C
19. A	44. F	69. B
20. A	45. F	70. A
21. C	46. D	71. T
22. B	47. B	72. F
23. B	48. D	73. T
24. C	49. A	74. T
25. B	50. B	75. T